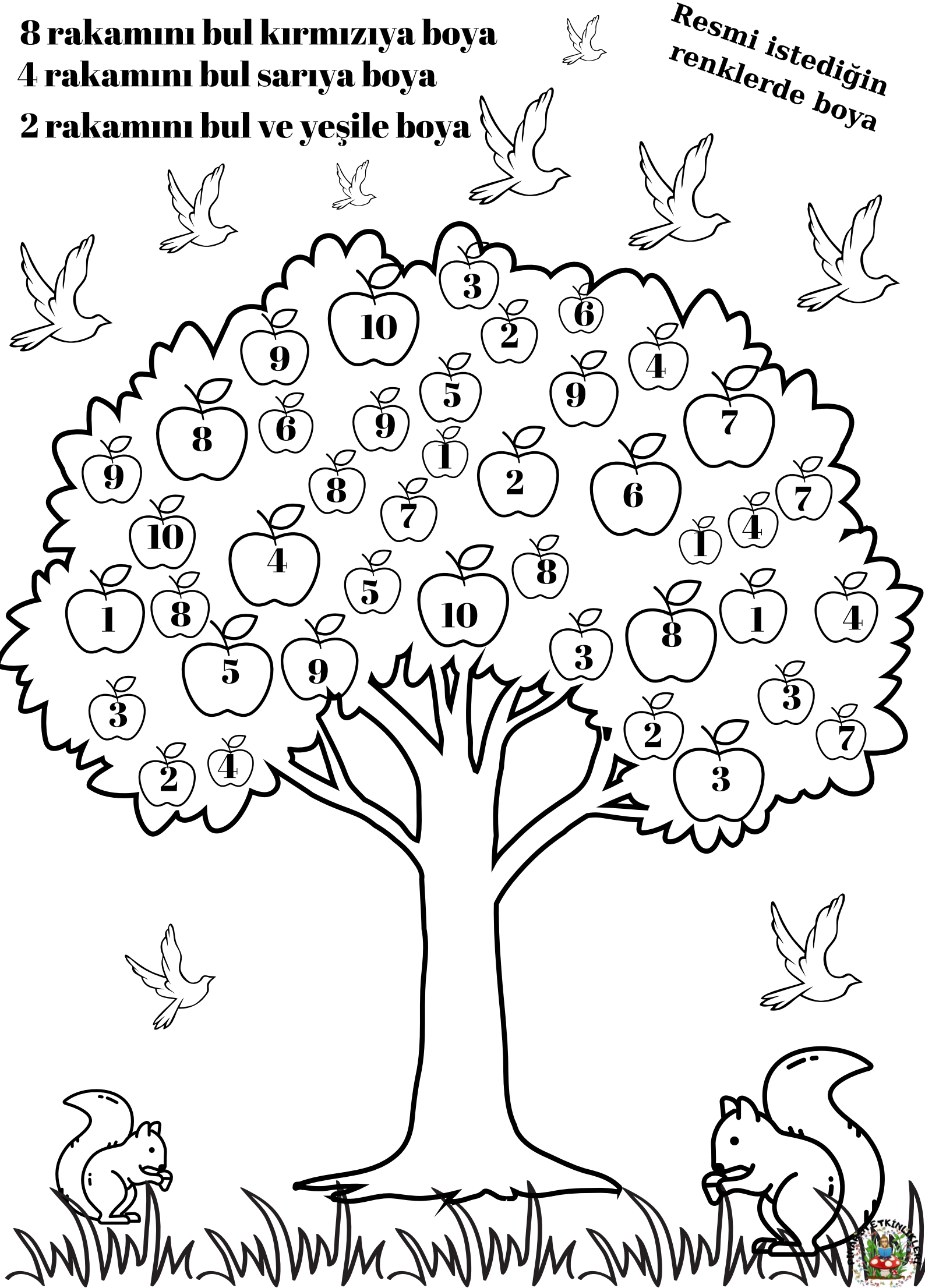

8 rakamını bul kırmızıya boya
4 rakamını bul sarıya boya
2 rakamını bul ve yeşile boya

Resmi istediğin renklerde boya

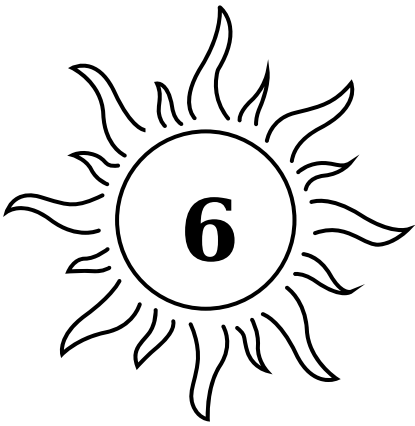

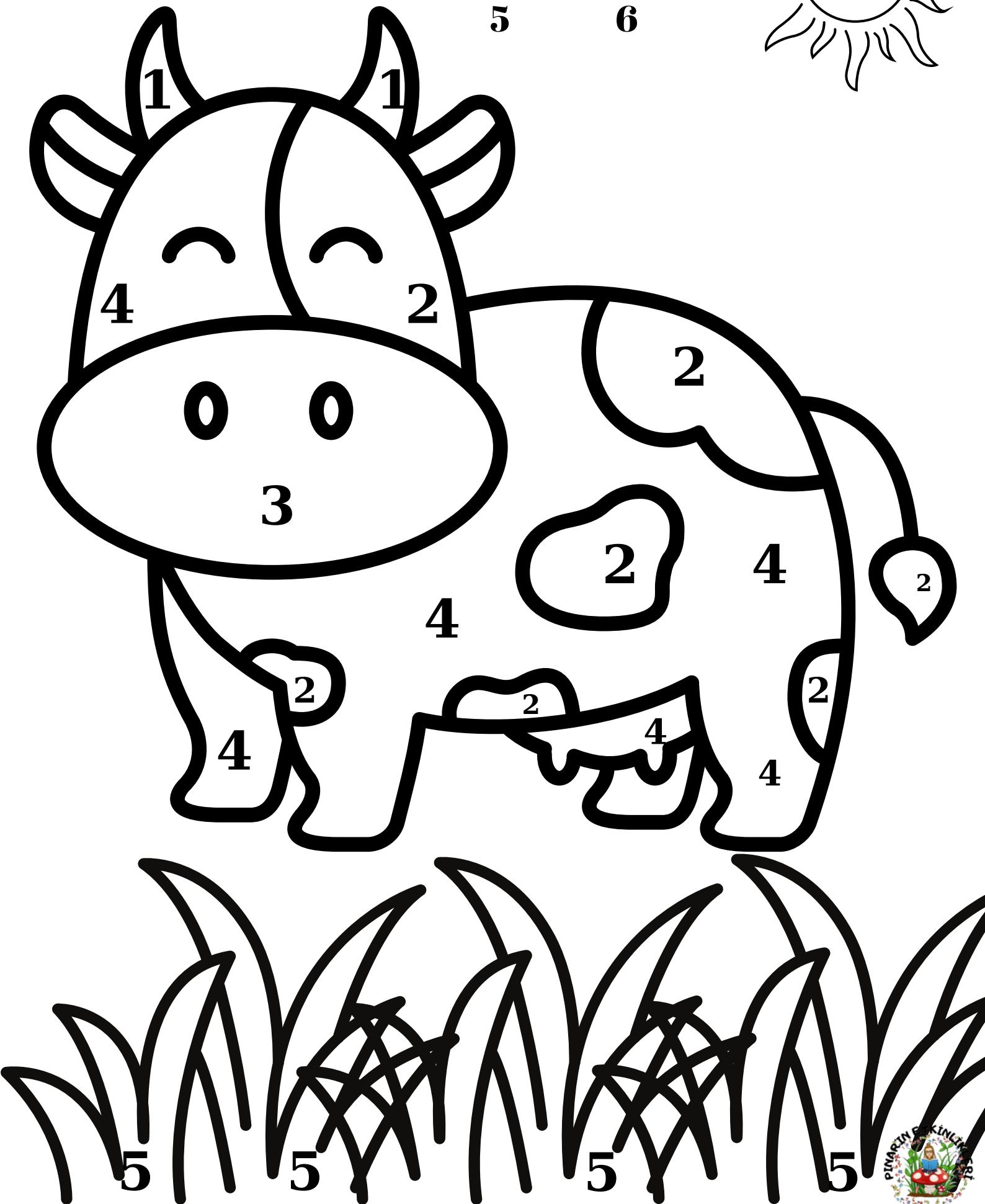

Khvrengi 1 Siyah 2 Pembe 3 Beyaz 4

Yeşil 5 Sarı 6

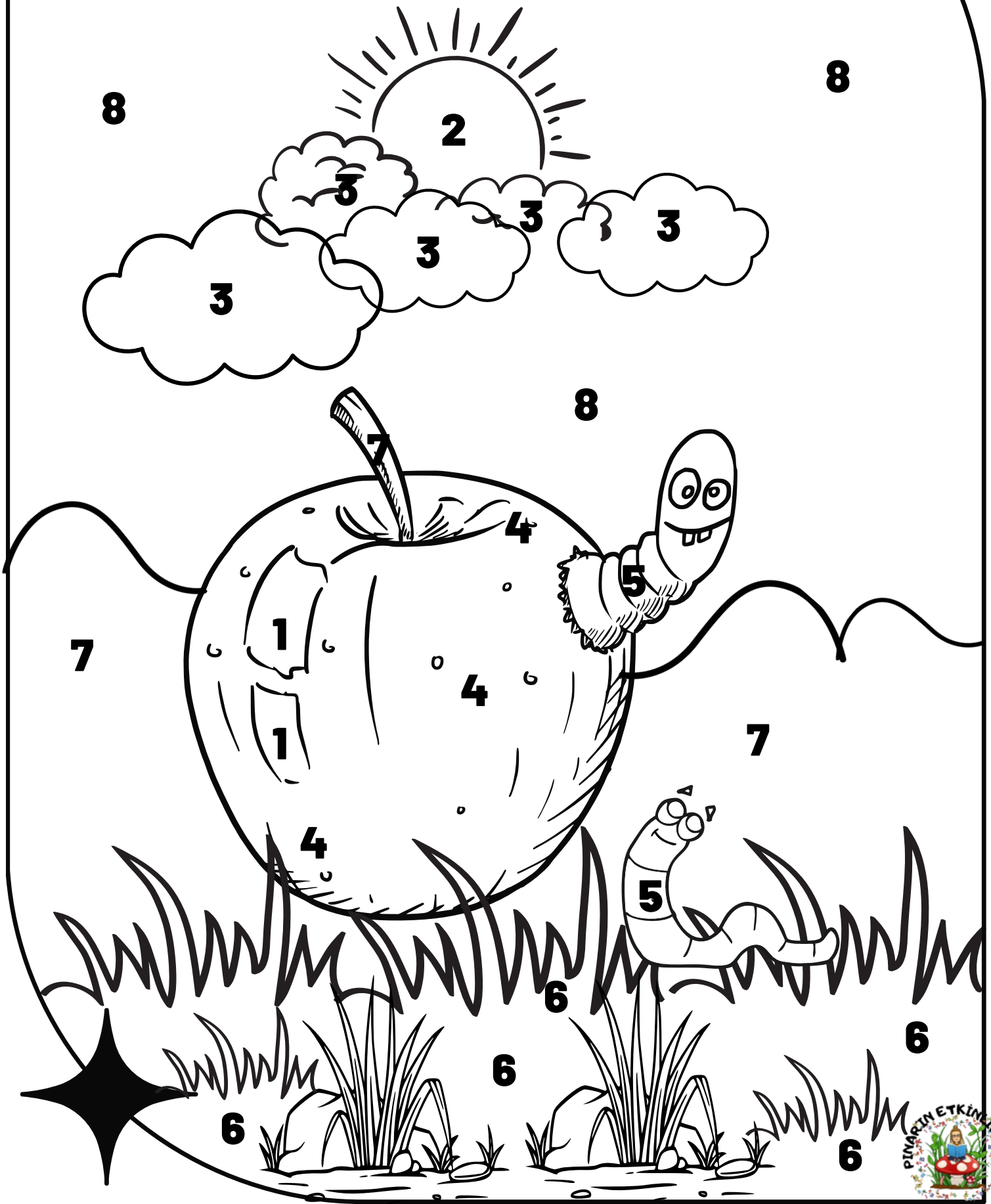

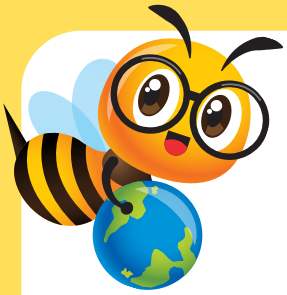

1 Beyaz 2 Sarı 3 Mavi 4 Kırmızı

5 Pembe 6 Yeşil 7 Kahverengi 8 Açık mavi

A SESİ

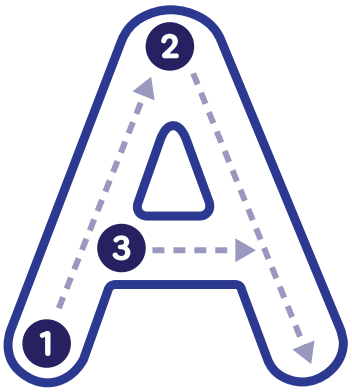

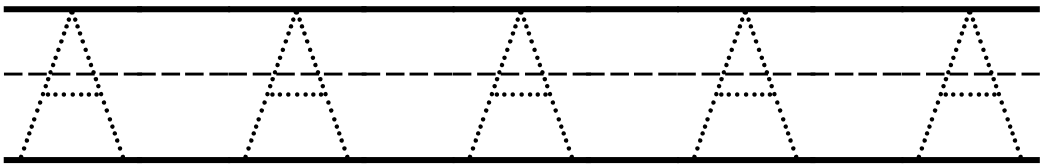

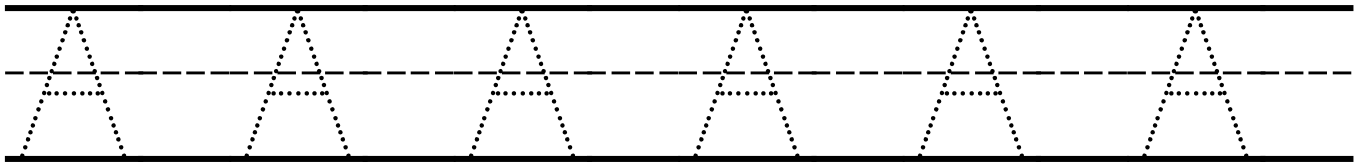

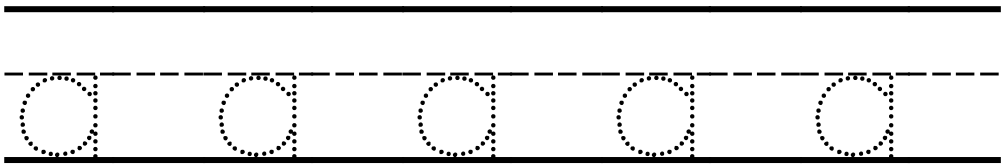

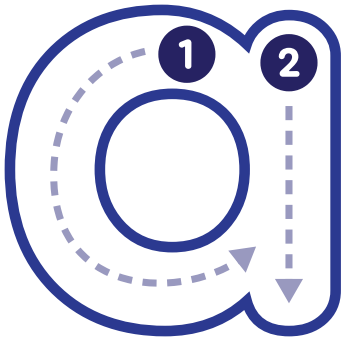

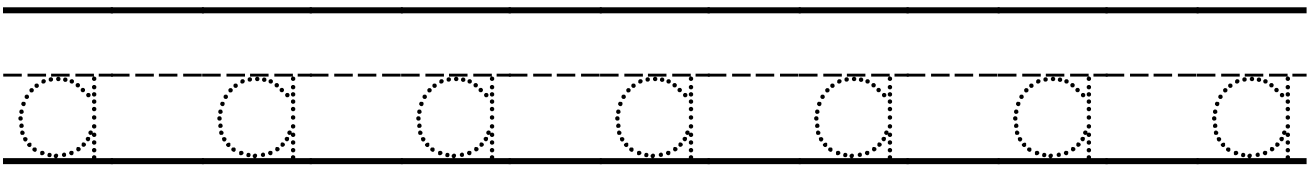

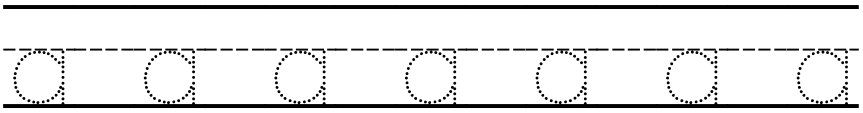

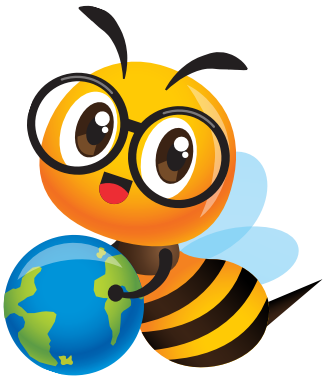

PINARIN ETKİNLİKLERİ

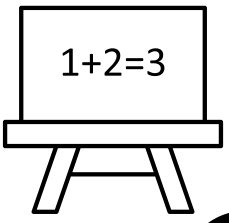

BASİT PROBLEMLER

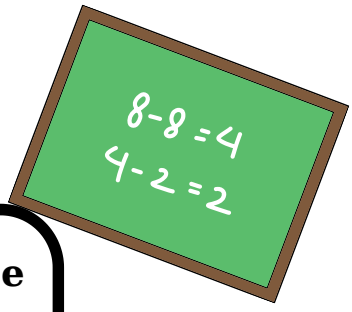

Ömer'in 5 tane kurabiyesi vardı 6 tane de Ayşe getirdi ikisinin toplamda kaç tane kurabiyesi oldu ?

cevap:

Ebru'nun 10 tane balonu vardı. Şişirirken 4 tanesi patladı. Ebru'nun kaç tane balonu kaldı ?

cevap:

Ahmet'in 15 tane simidi vardı 5 tane daha simit aldı. Ahmet'in kaç simidi oldu?

cevap:

Furkan'ın 12 tane arabası vardı. Kardeşi oynarken 5 tanesini kırdı. Furkan'ın kaç tane sağlam arabası kaldı ?

cevap:

Benim 9 tane kalemim var. Annem 10 tane daha kalem aldı. Benim kaç kalemim oldu ?

cevap:

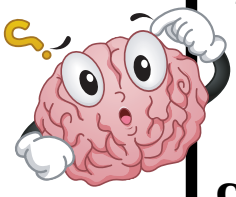

PINARIN ETKİNLİKLERİ

Boş Dolu

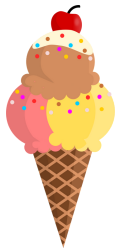

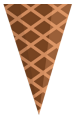

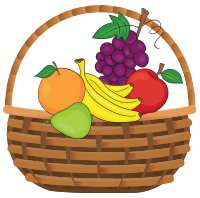

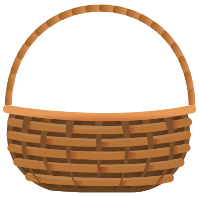

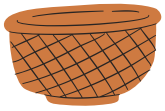

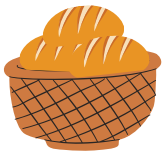

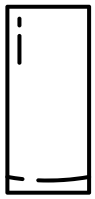

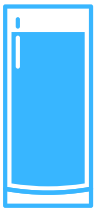

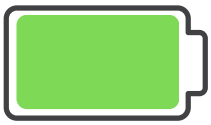

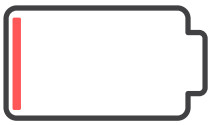

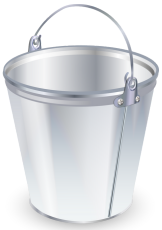

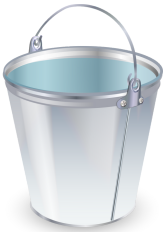

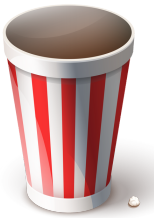

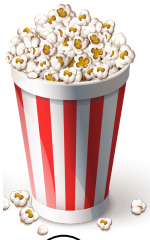

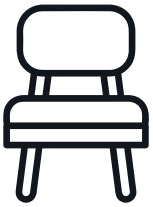

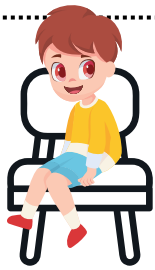

- **Aşağıdaki resimlerde dolu olanı işaretle.**

ÇIKARMA YAPIYORUM

10 - 6 =	20 - 12 =
5 - 0 =	16 - 16 =
9 - 3 =	15 - 7 =
7 - 5 =	18 - 9 =
8 - 2 =	13 - 5 =
6 - 1 =	11 - 4 =
8 - 8 =	14 - 10 =
4 - 1 =	19 - 11 =
12 - 6 =	17 - 4 =
15 - 10 =	19 - 7 =
14 - 9 =	13 - 6 =

PINARIN ETKİNLİKLERİ

Çizgi çalışması

Kırmızı çizgi ile gösterilen şekilde yarım daireleri tamamlayın.

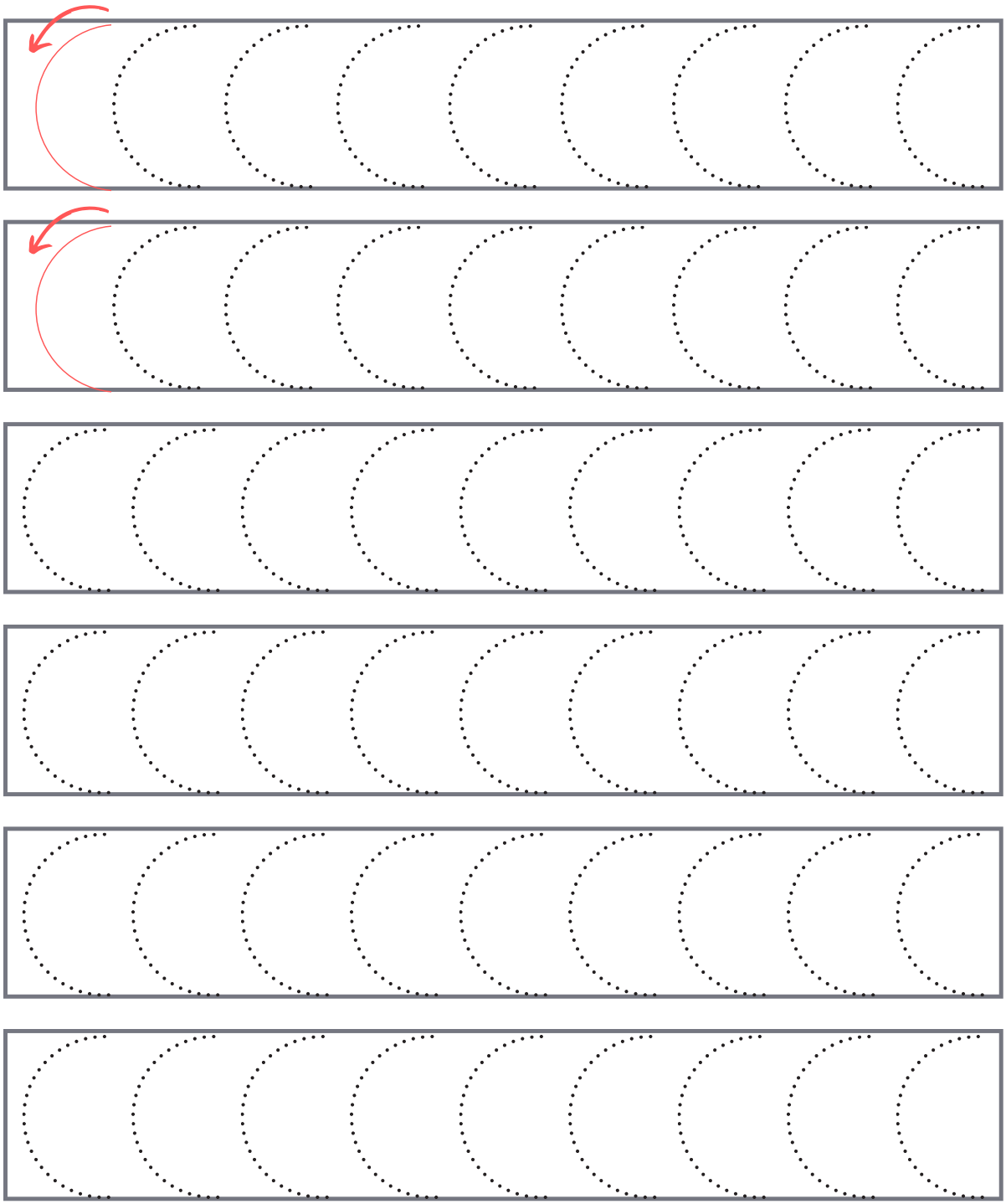

PINARIN ETKİNLİKLERİ

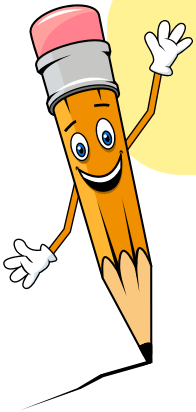

Çizgi Çalışması

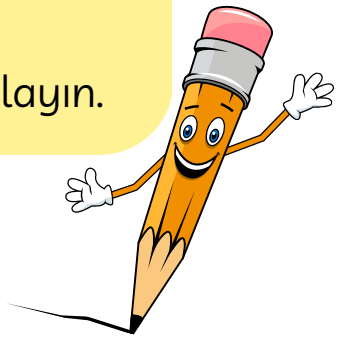

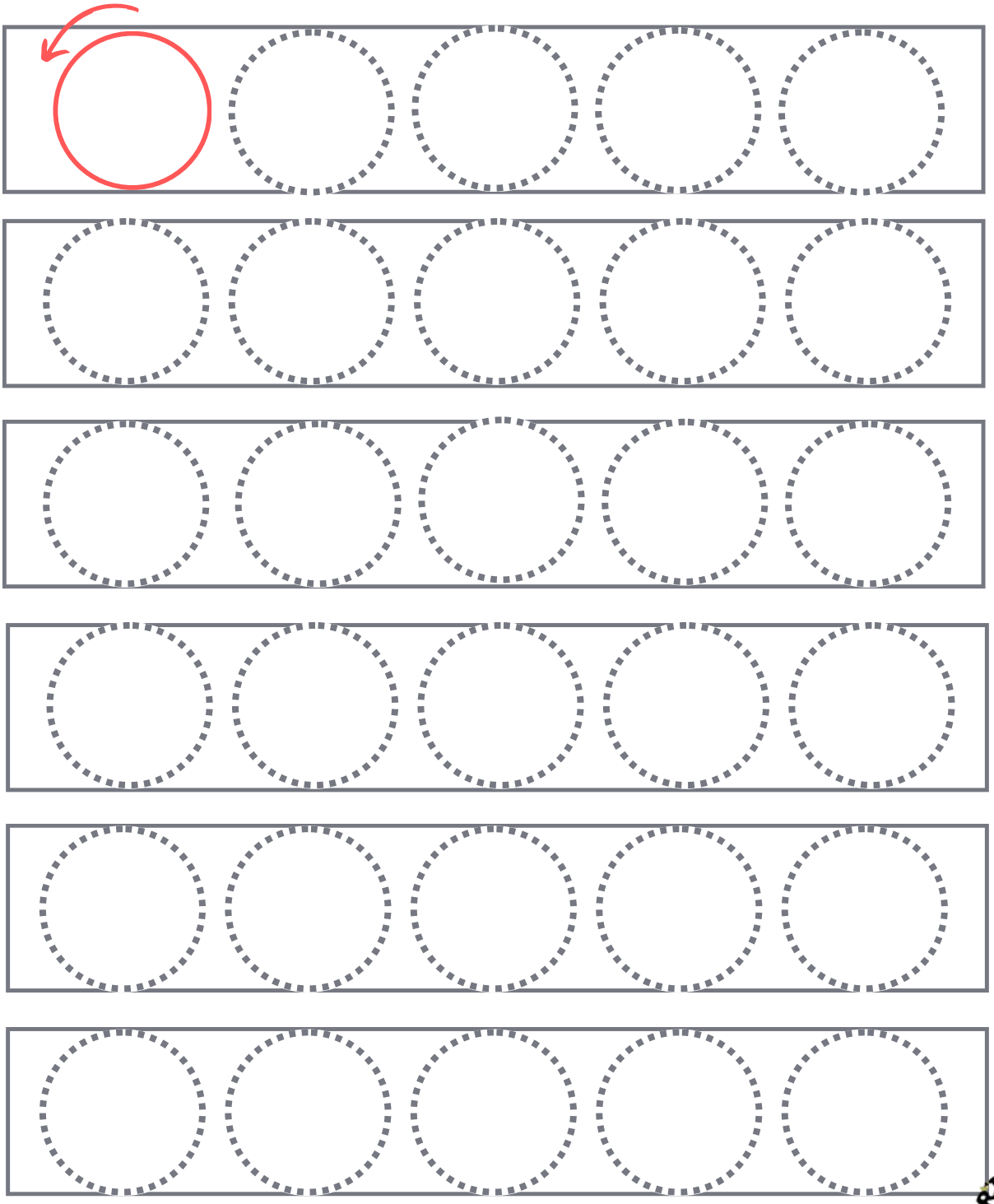

Kırmızı çizgi ile gösterilen şekilde daireleri tamamlayın.

PINARIN ETKİNLİKLERİ

Ee

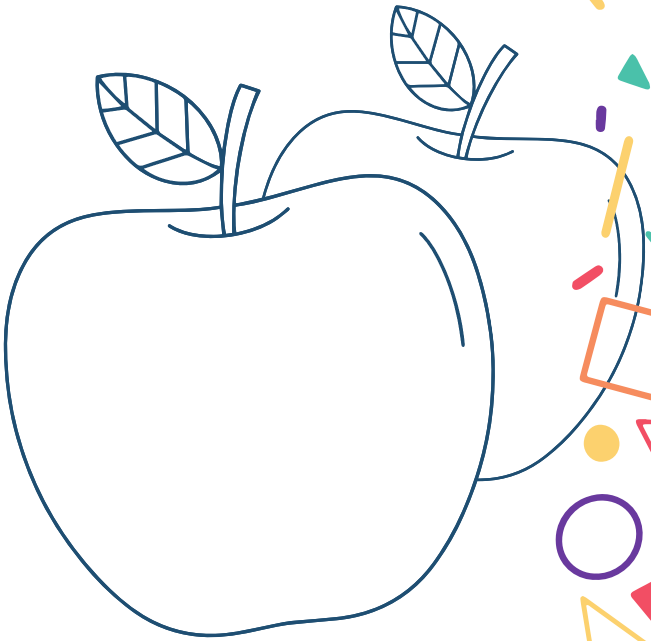

E

e

PINARIN ETKİNLİKLERİ

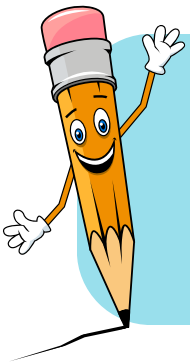

Çizgi çalışması

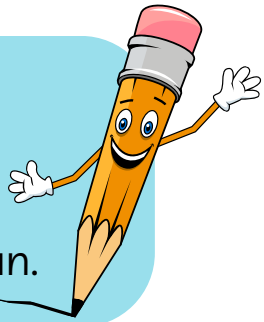

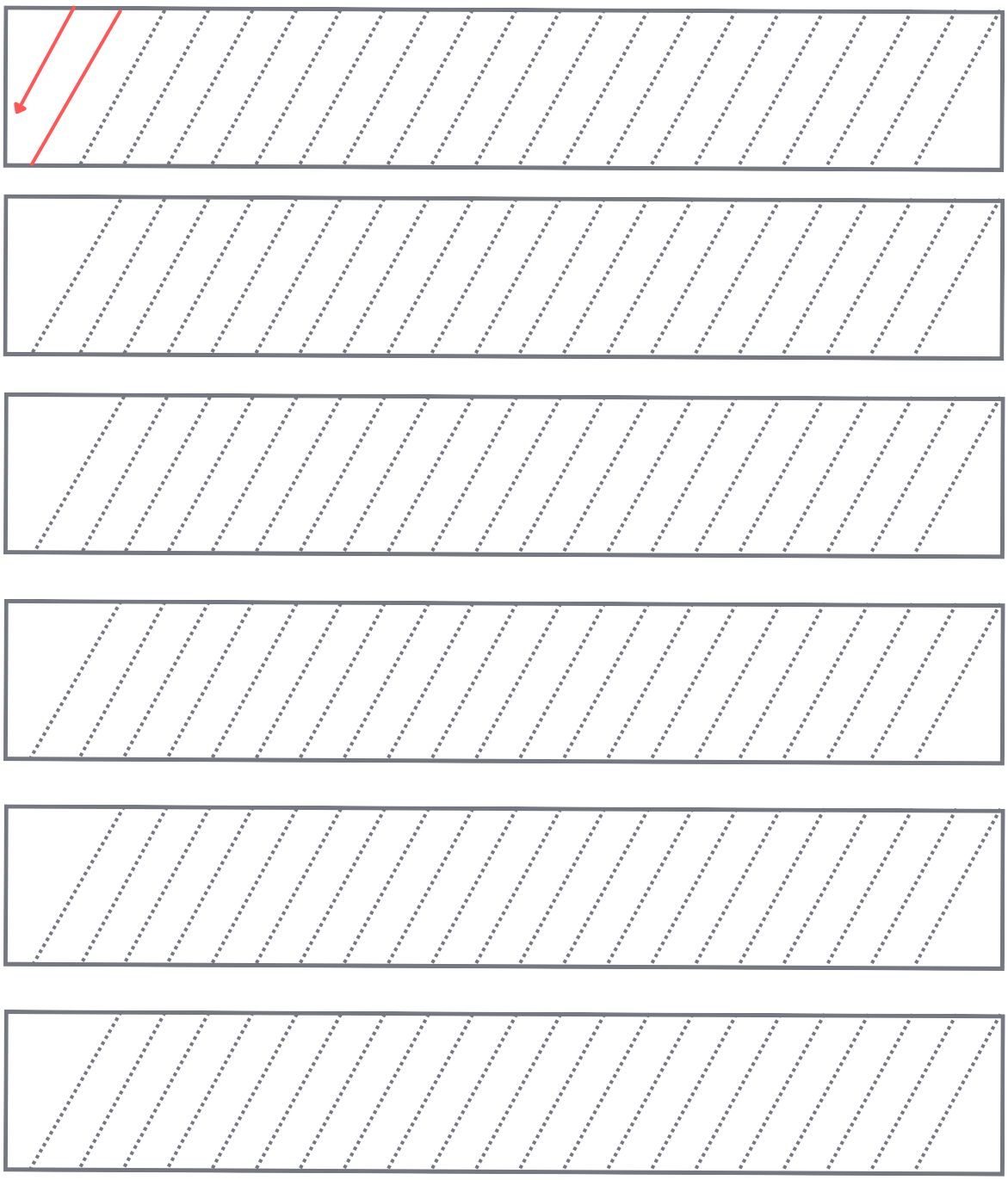

Kırmızı çizgi ile gösterilen şekilde çizgileri tamamlayın.

PINARIN ETKİNLİKLERİ

Kontrol Bende!

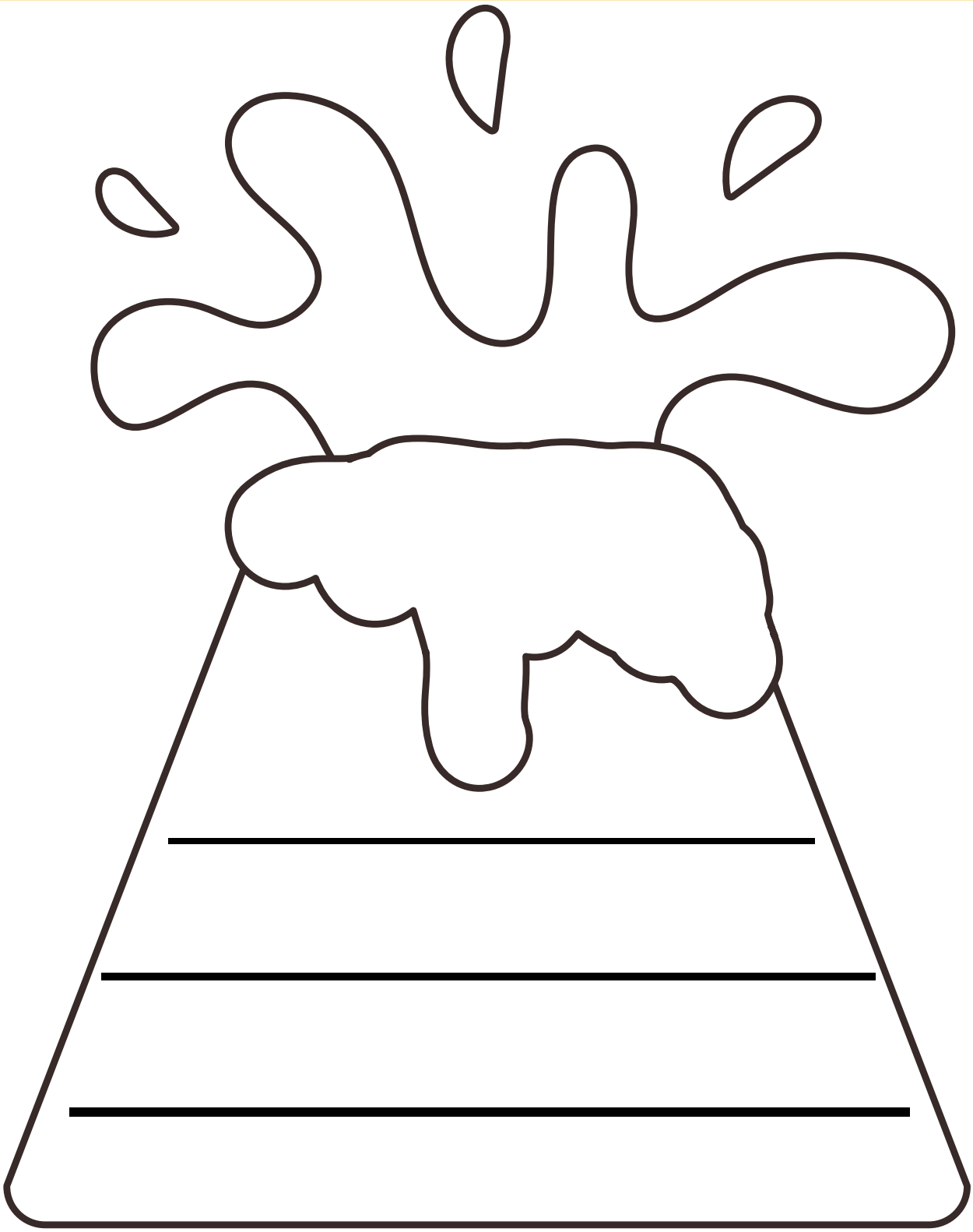

Duygu aşamalarına göre aşağıdaki volkanı boyayalım.

Kızgın

Üzgün

Sevinçli

Mutlu

GÖRSEL ZEKA

Aşağıdaki görselin aynısını kodlayalım

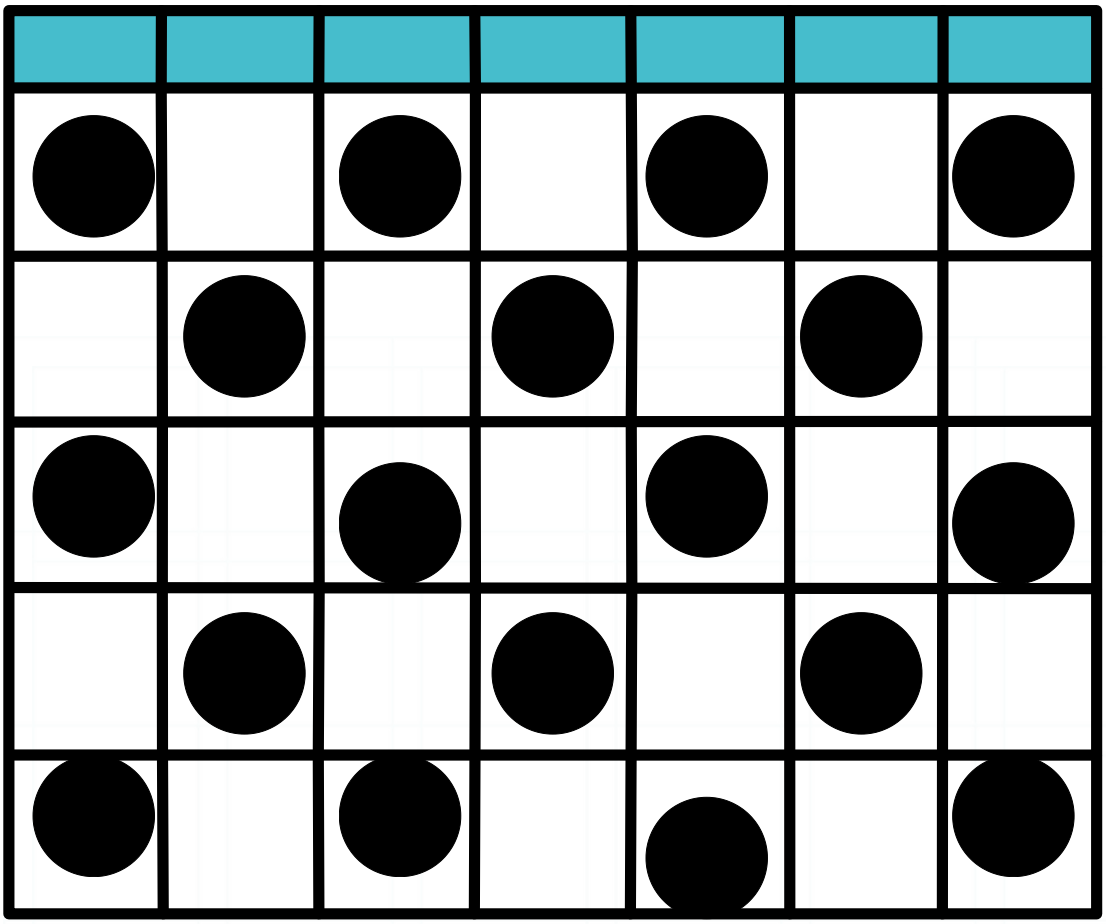

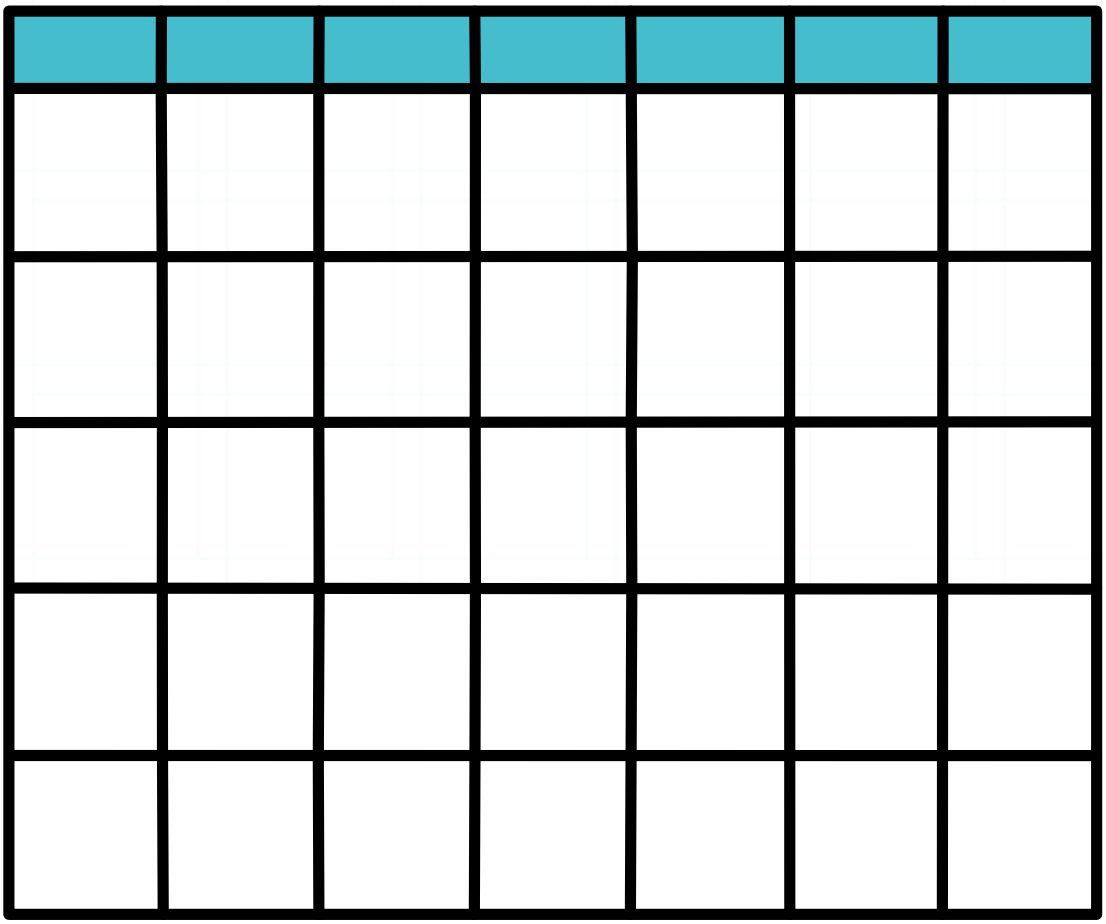

NELER ÖĞRENDİK

Islak olan kıyafetleri boya, kuru olanları daire içine al

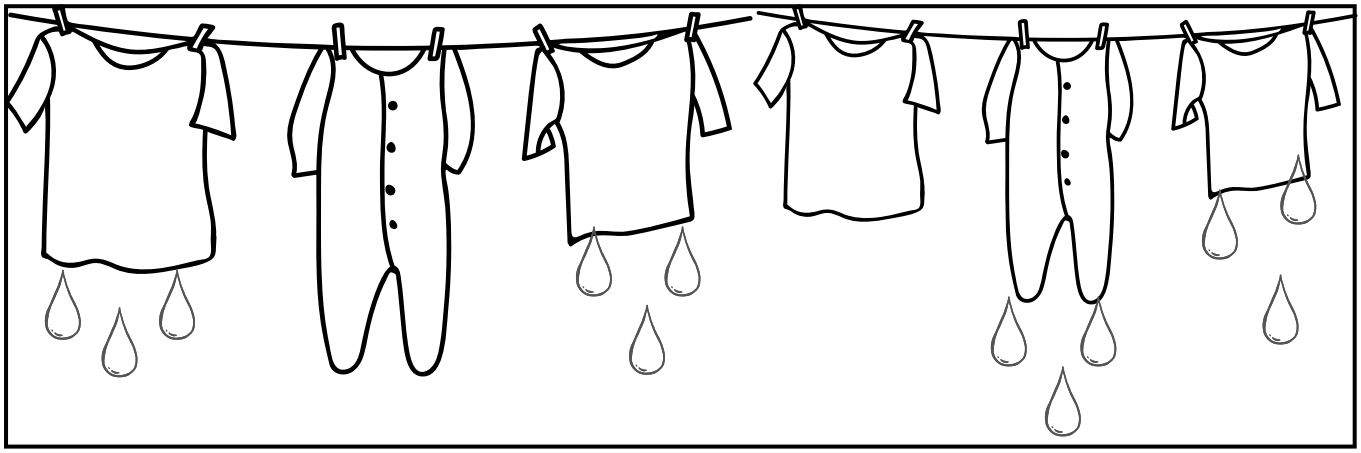

Eski olan kıyafetlere x işareti koy, yeni olanları boya

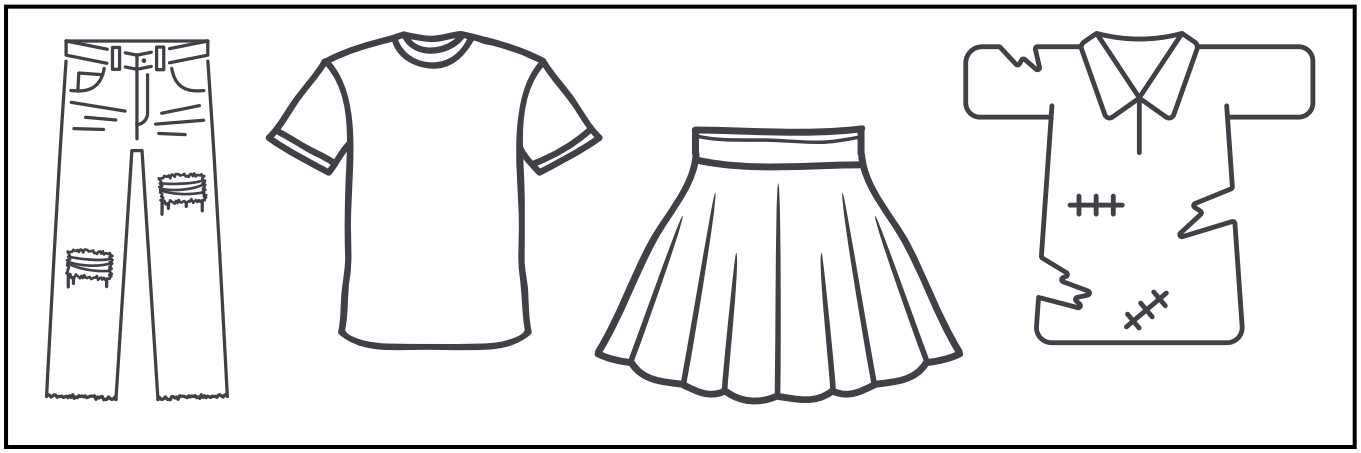

Kirli olan kıyafetleri boya,temiz olanları daire içine al

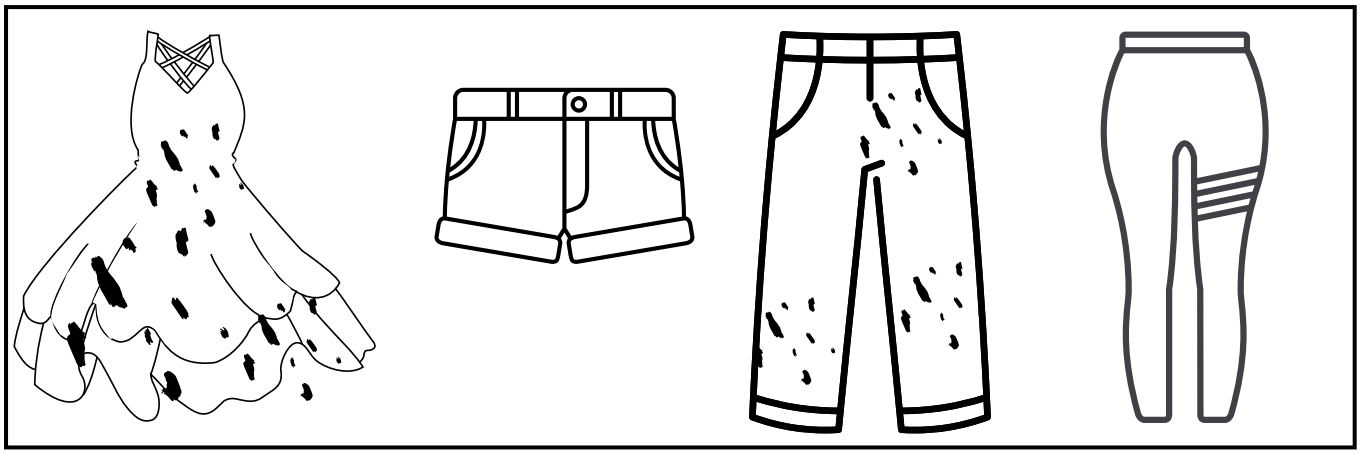

Karışık Çizgi Çalışmaları

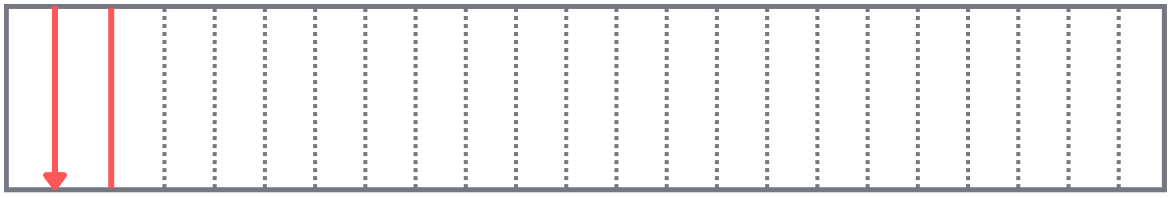

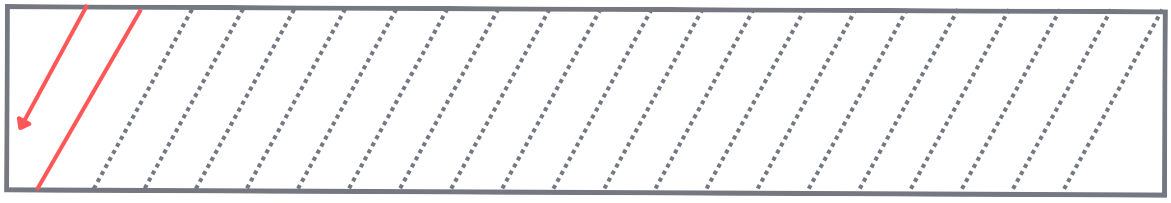

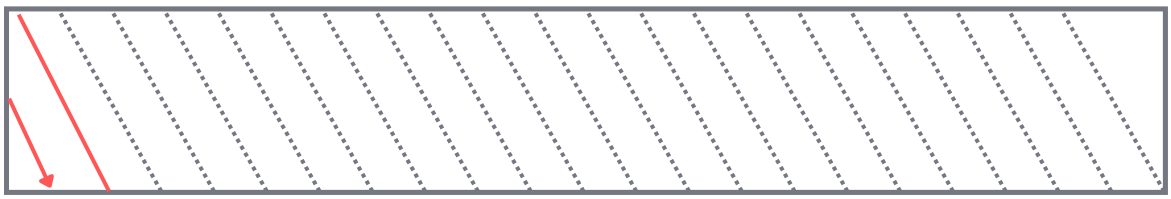

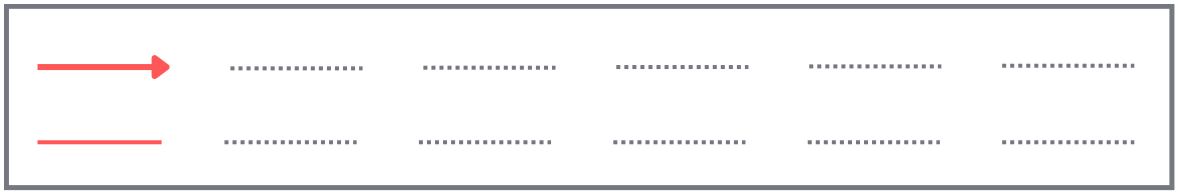

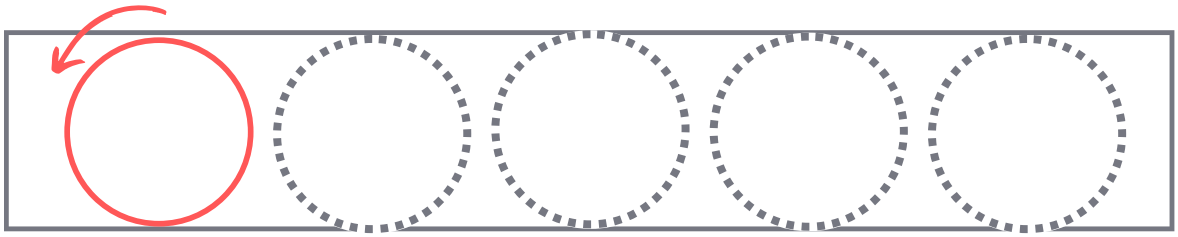

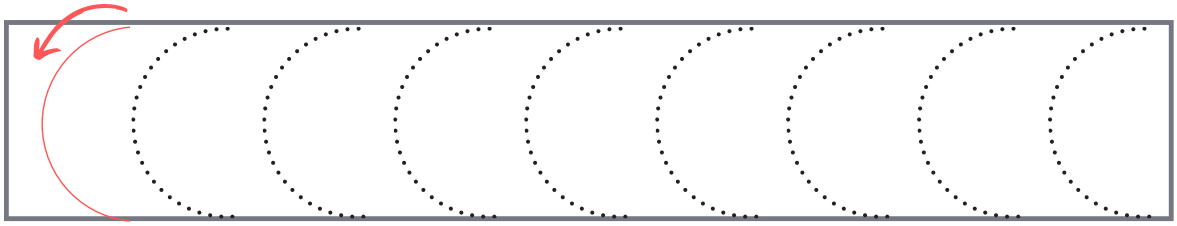

Kırmızı çizgi ile gösterilen şekilde çizgileri tamamlayın.

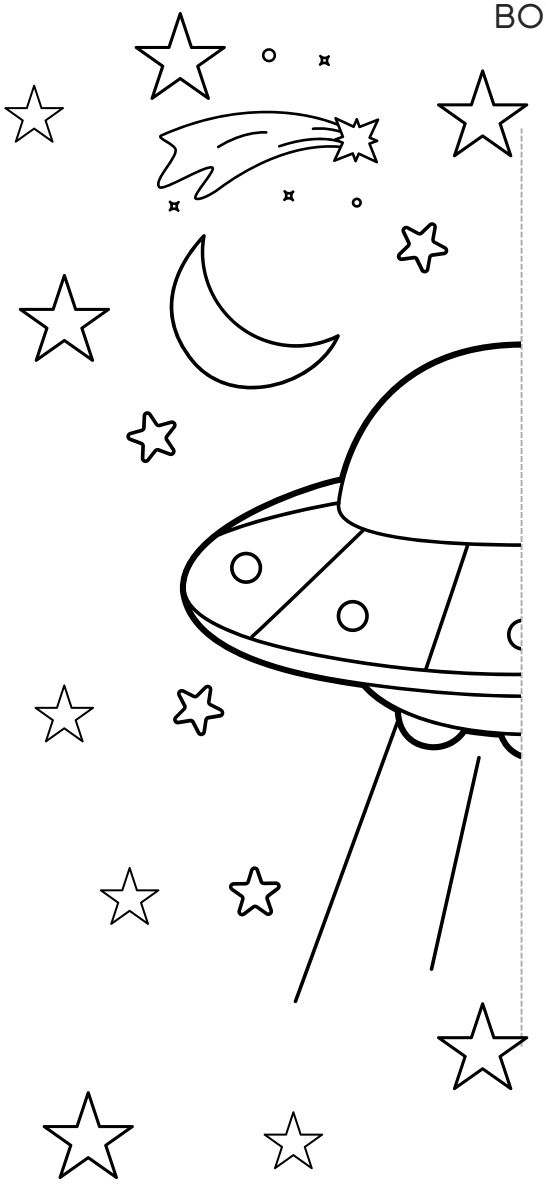

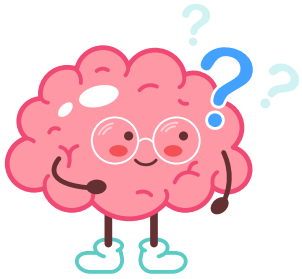

Resmi Tamamla

RESMİN EKSİK PARÇASINI TAMAMLA VE BOYA

GÖRSEL ZEKA

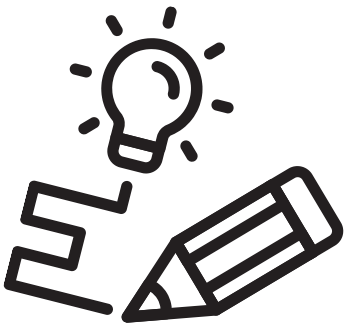

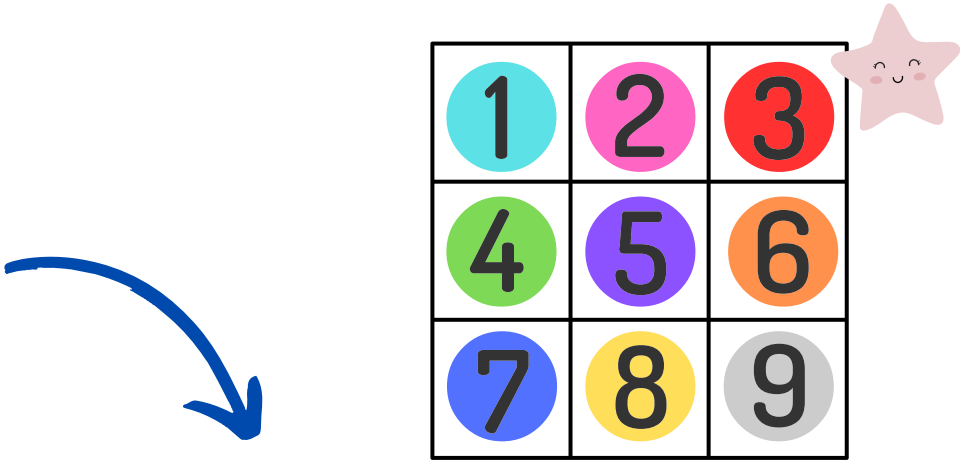

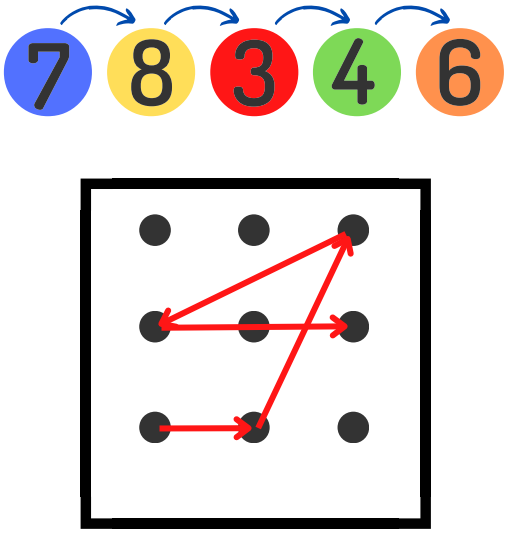

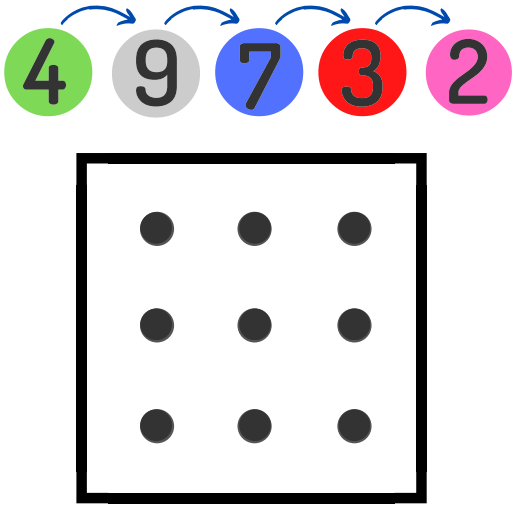

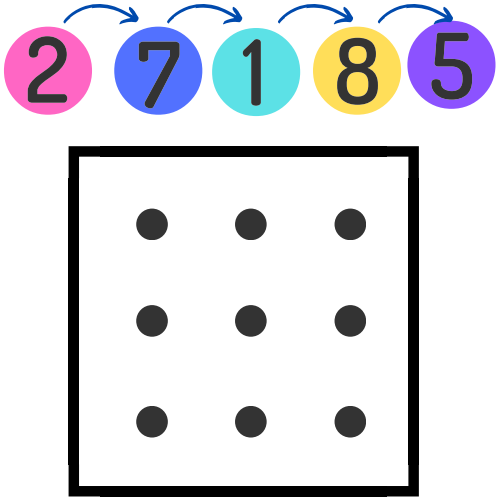

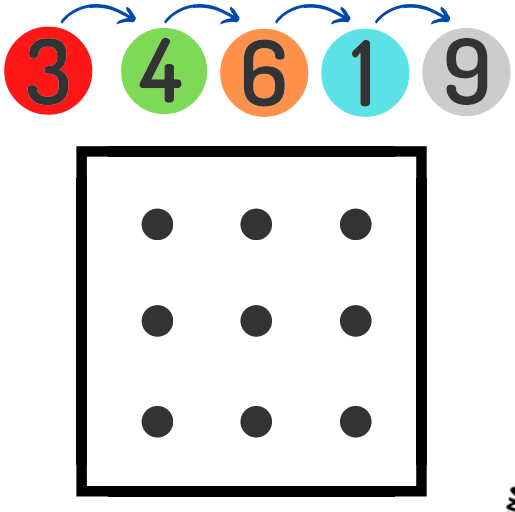

Aşağıdaki örnekteki gibi görsellerin üzerindeki rakamları takip ederek çizgi ile birleştirelim

PINARIN ETKİNLİKLERİ

Topları Kodla

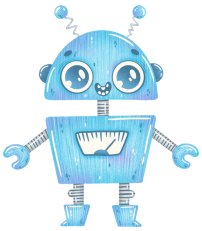

- Aşağıdaki toplara karşılık gelen rakamlara bakarak, alttaki kutucukları doldur.

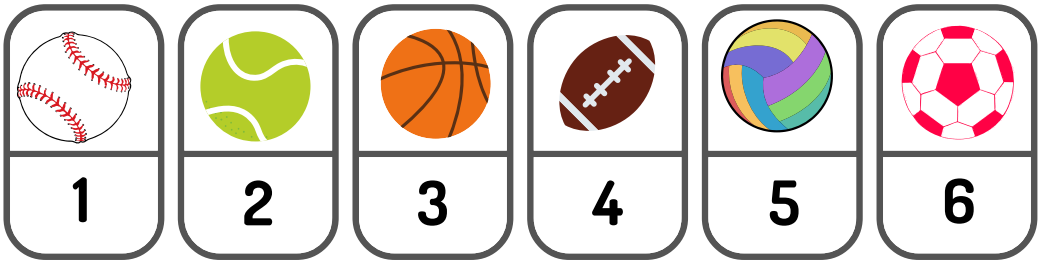

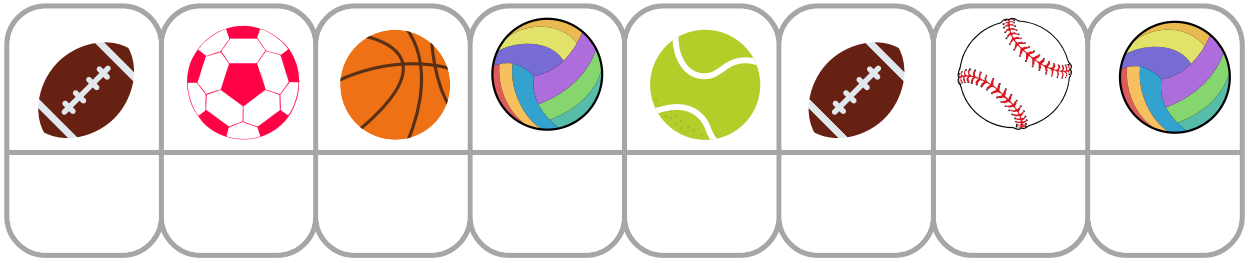

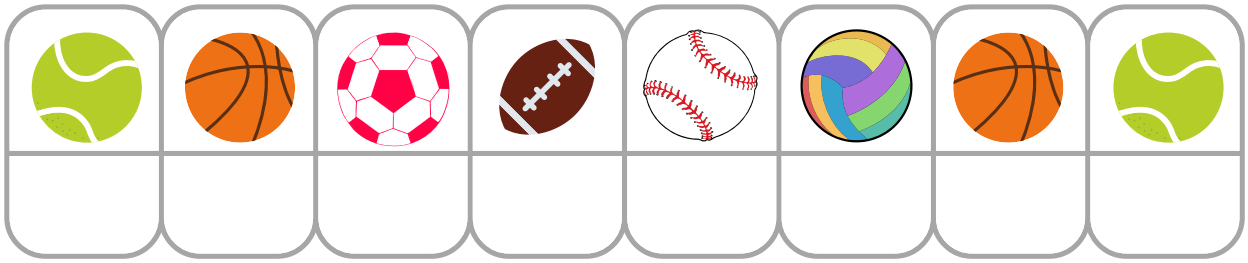

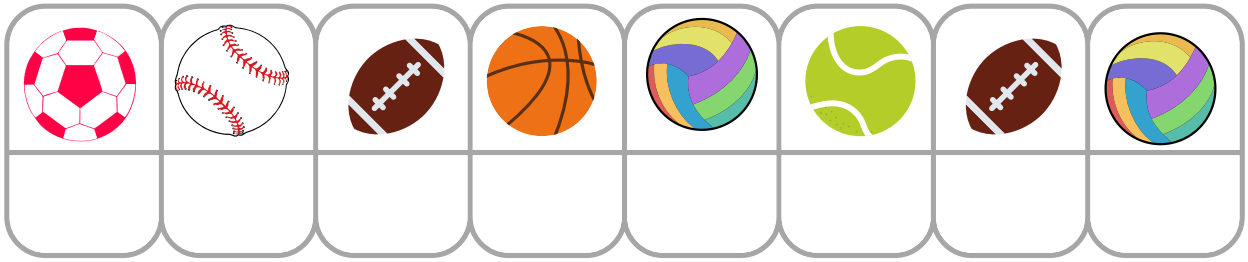

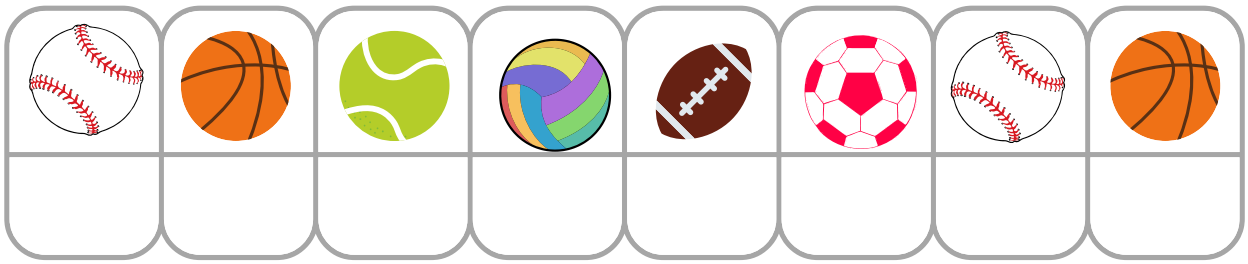

PINARIN ETKİNLİKLERİ

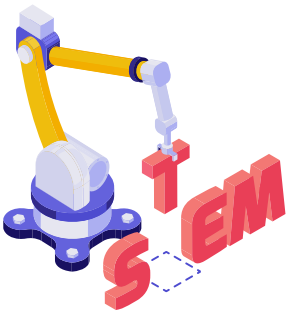

Oklarla Kodla

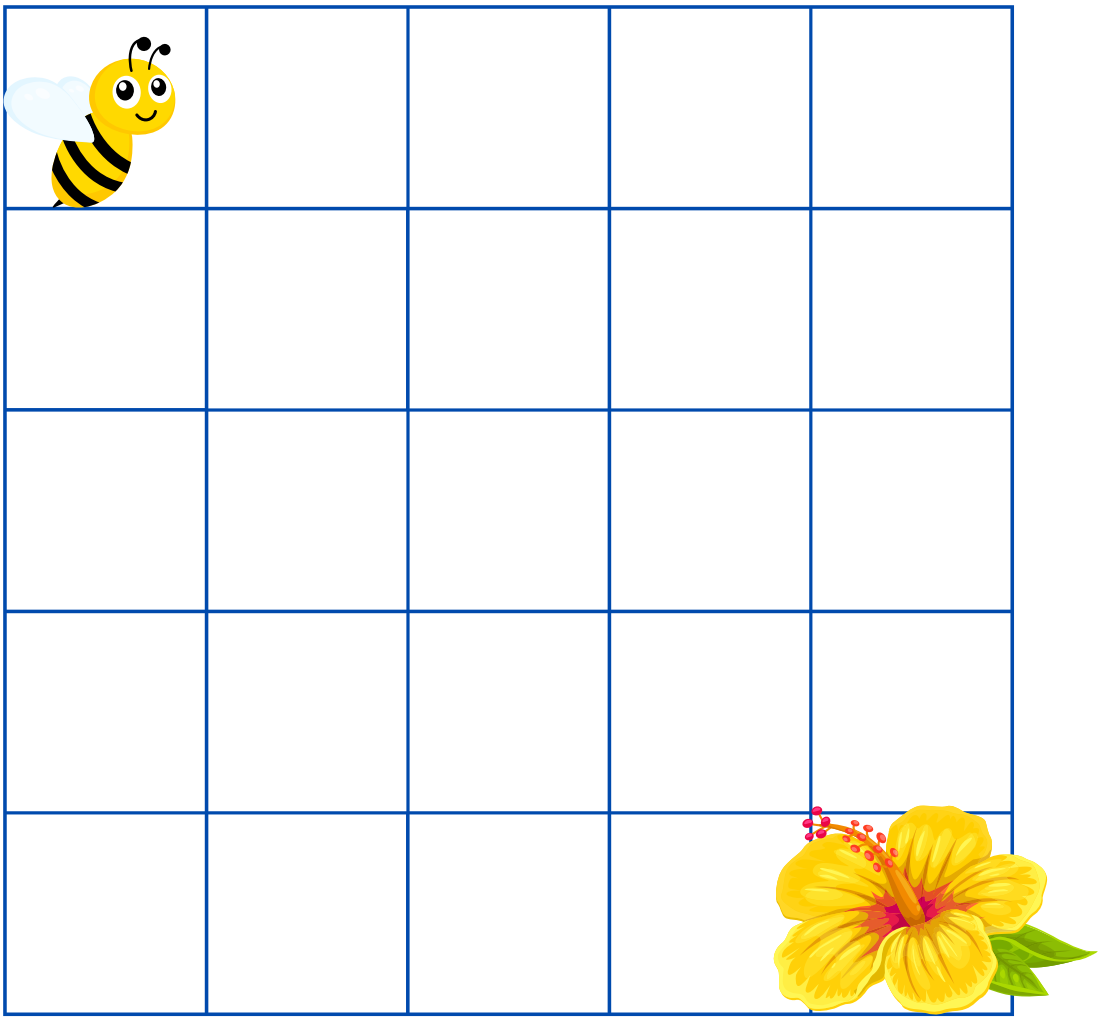

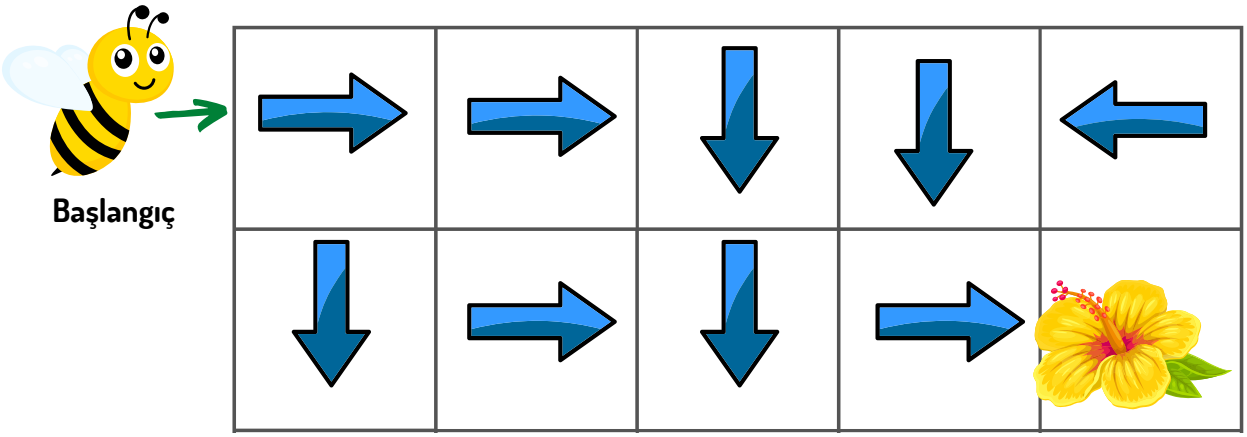

- Arıyı aşağıdaki yönergeleri kullanarak çiçeğe ulaştır.

Kodlama Alanı

PINARIN ETKİNLİKLERİ

KODLAMA

AŞAĞIDAKİ GÖRSELLERİ YANDAKİ ÖRNEKLERE BAKARAK KODLAYALIM.

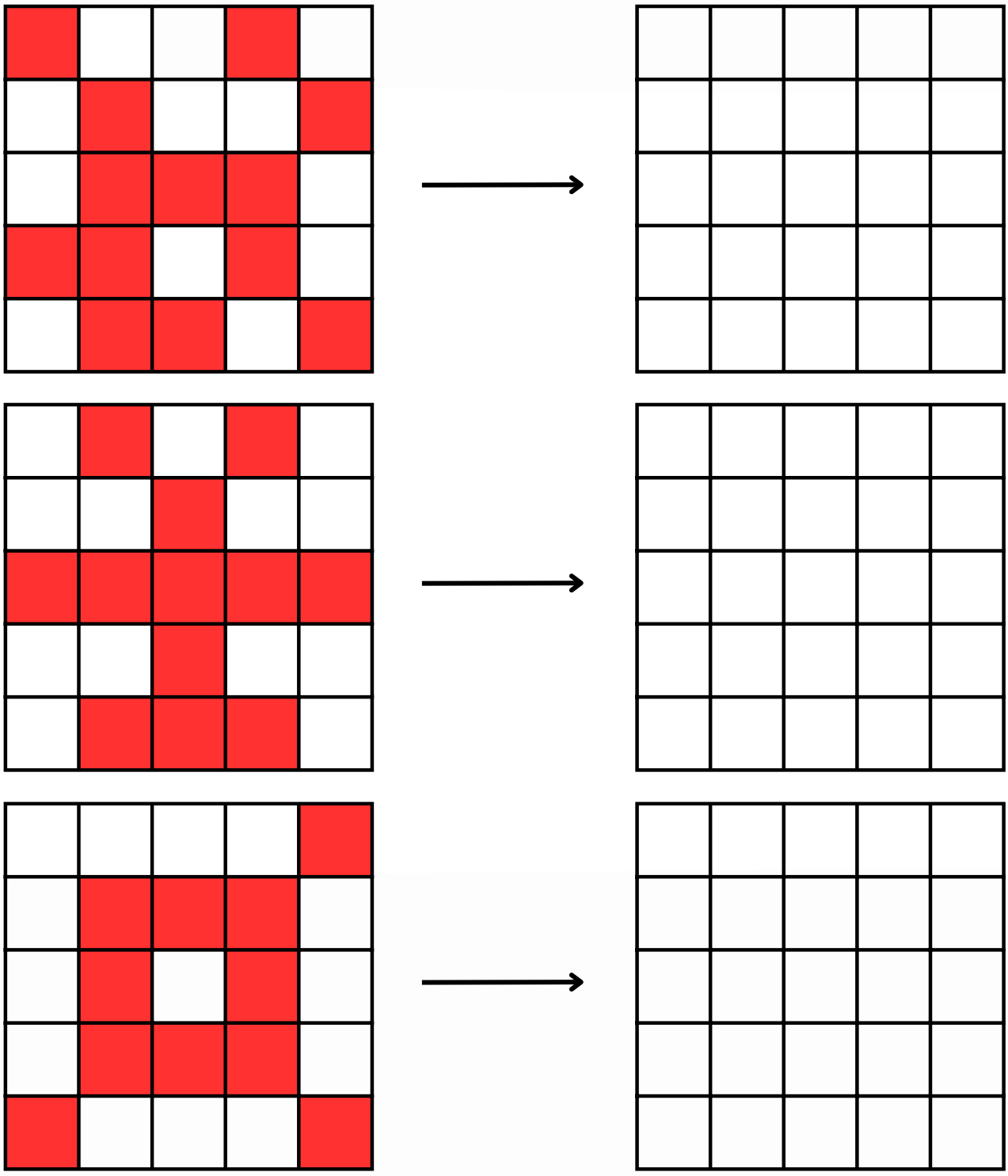

PINARIN ETKİNLİKLERİ

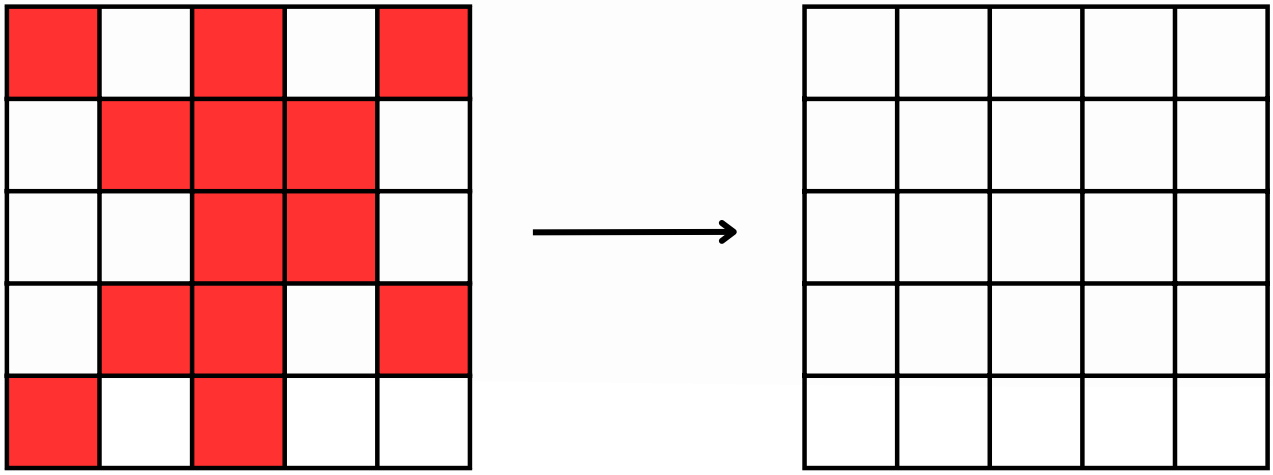

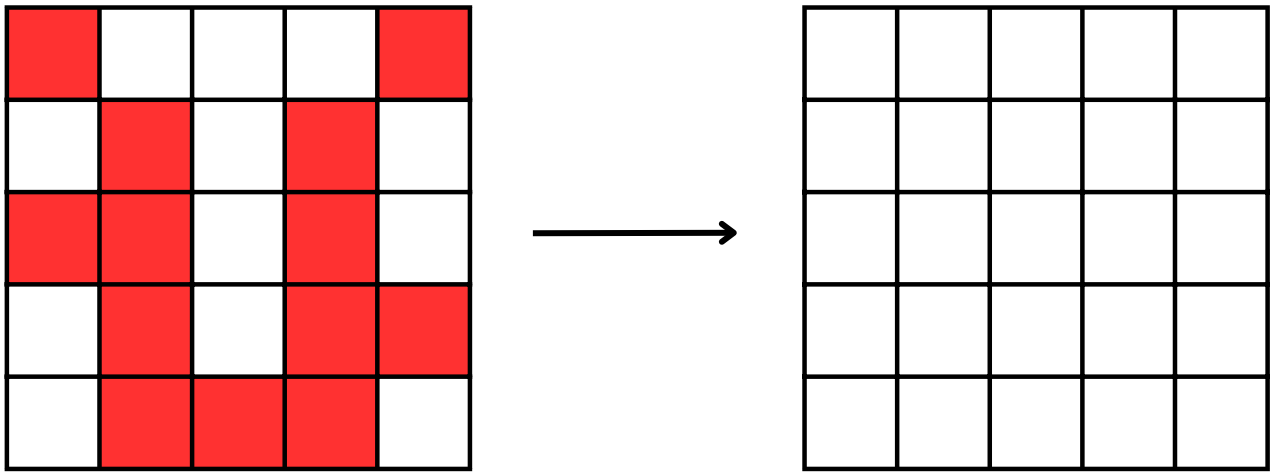

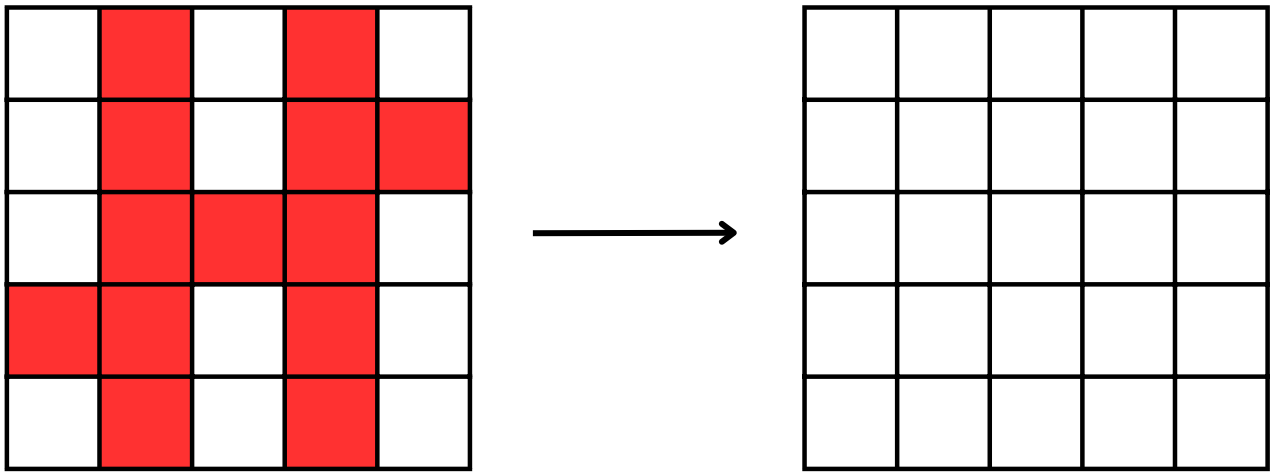

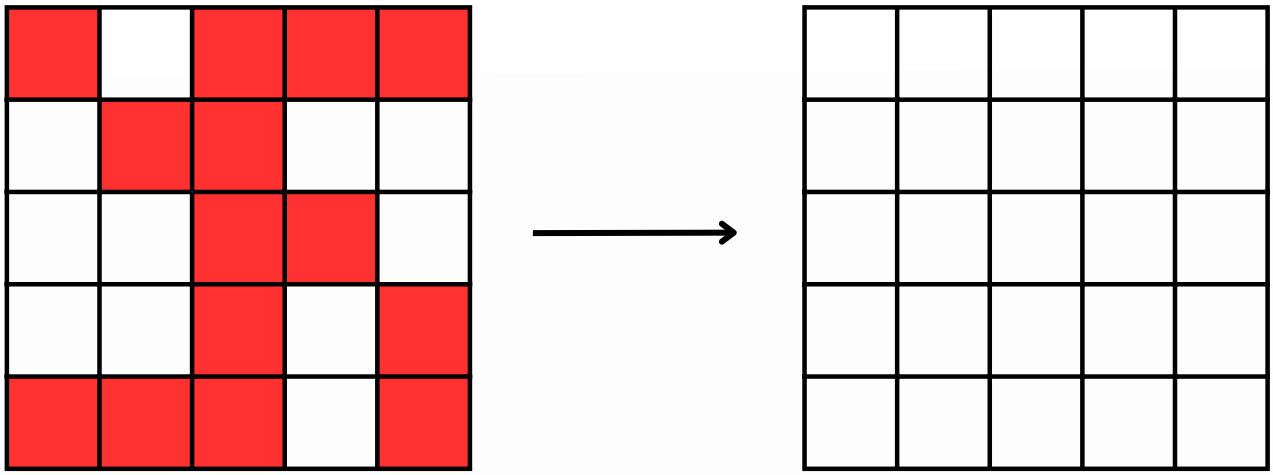

PINARIN ETKİNLİKLERİ

Köpeği doğru labirentten geçirerek kemiklere ulaştıralım

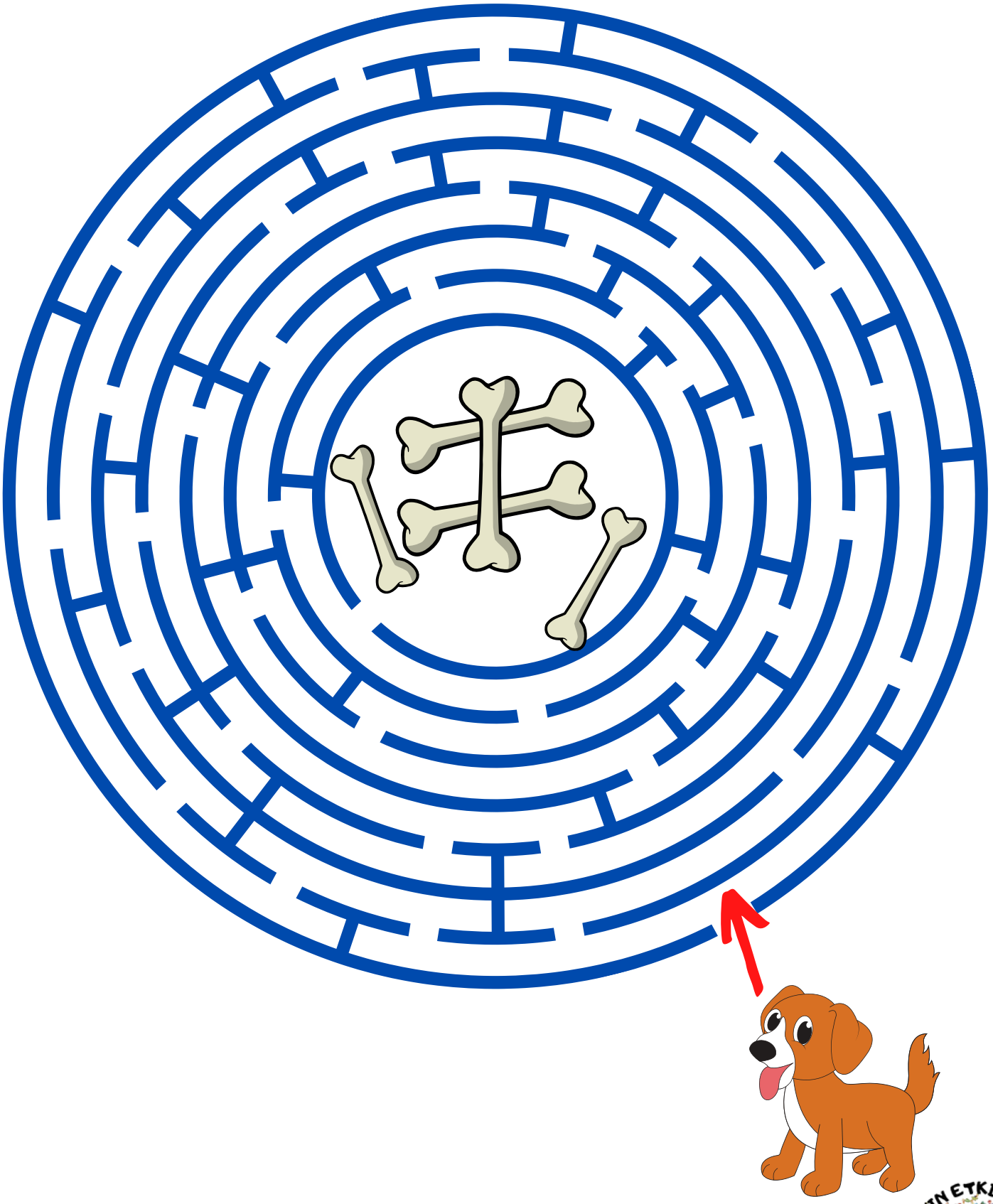

PINARIN ETKİNLİKLERİ

NELER ÖĞRENDİK

Hızlı olan hayvanı kahverengiye yavaş olan hayvanı siyaha boya

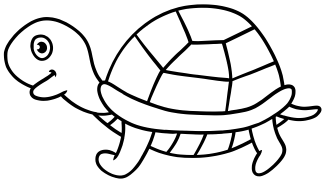
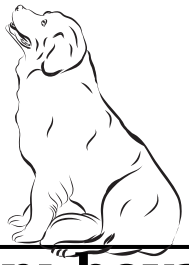
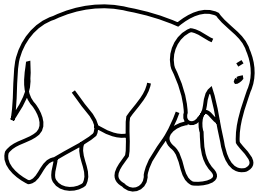
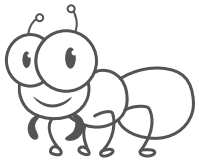

Tüysüz olan hayvanı boya, tüylü olana x işareti koy

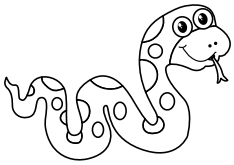
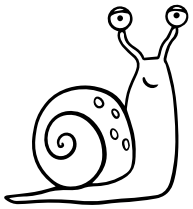
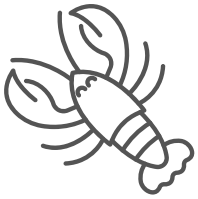
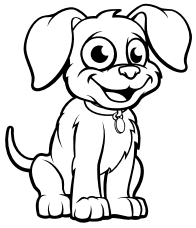

Kış uykusuna yatan hayvanı daire içine al, kümes hayvanını boya

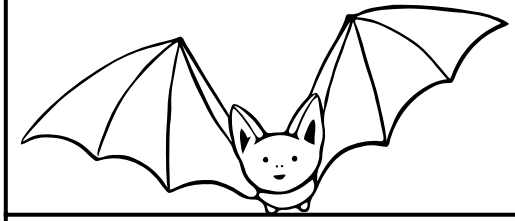
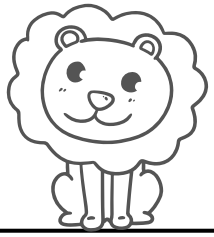
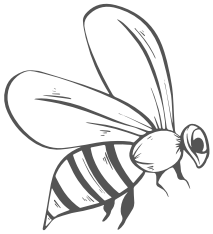
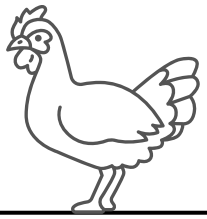

Büyük olan hayvanı boya, küçük olanı daire içine al

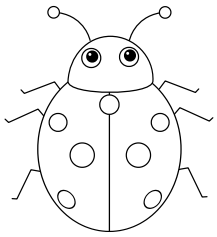
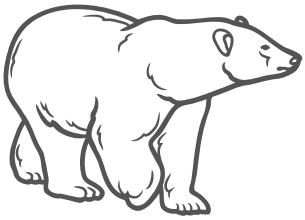
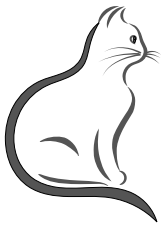
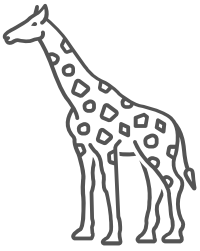

RİTMİK SAYMA

Boş kavanozlara gelmesi gereken sayıları yazalım.

10	.....	30	.....	50
.....	70	.....	90	.....
5	.....	15	.....	25
30	.....	40	.....	50

PINARIN ETKİNLİKLERİ

ÖNCE - SONRA

Aşağıdaki kutucuklara sayılardan önce ve sonra gelen sayıları yazalım.

	6	

	4	

	8	

	2	

	1	

	9	

	5	

	7	

18
19
20

	3	

	10	

PINARIN ETKİNLİKLERİ

0 7 9

9 7 0

ÖNCE - SONRA

18
19
20

	9	

	10	

8		

	13	

17		

	16	

		20

	19	

11		

14		

1

2

3

PINARIN ETKİNLİKLERİ

Görsellerin altındaki sayı kadar kutuları boyayalım.

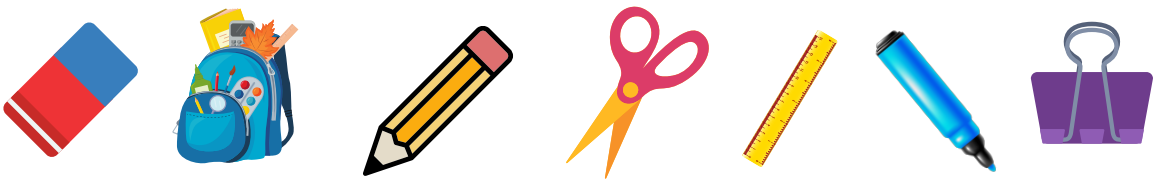

4 6 8 3 5 9 7

PINARIN ETKİNLİKLERİ

Aşağıdaki resimleri rakamlara uygun boyayalım

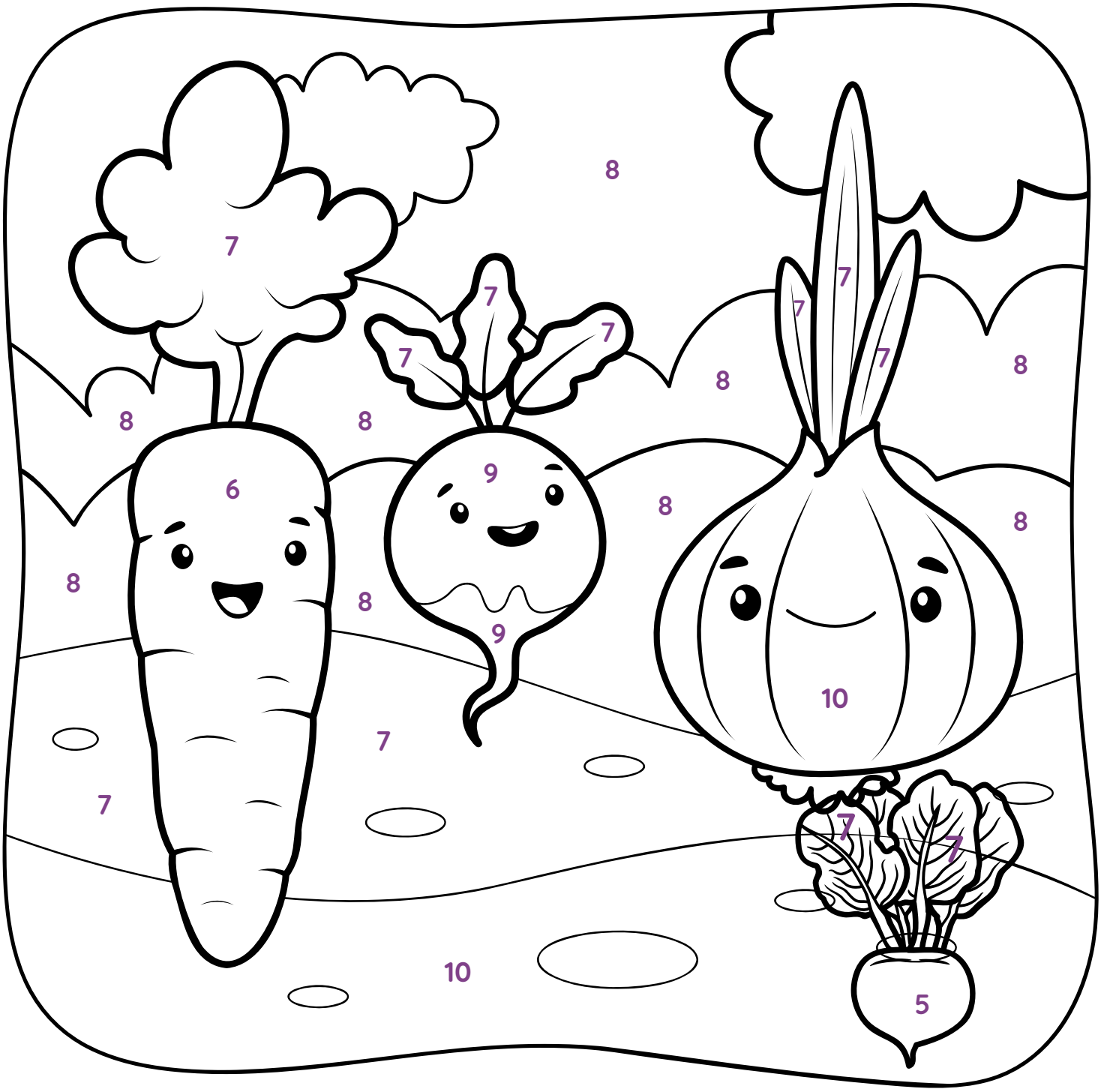

5 6 7 8 9 10

Aşağıdaki resimleri rakamlara uygun boyayalım

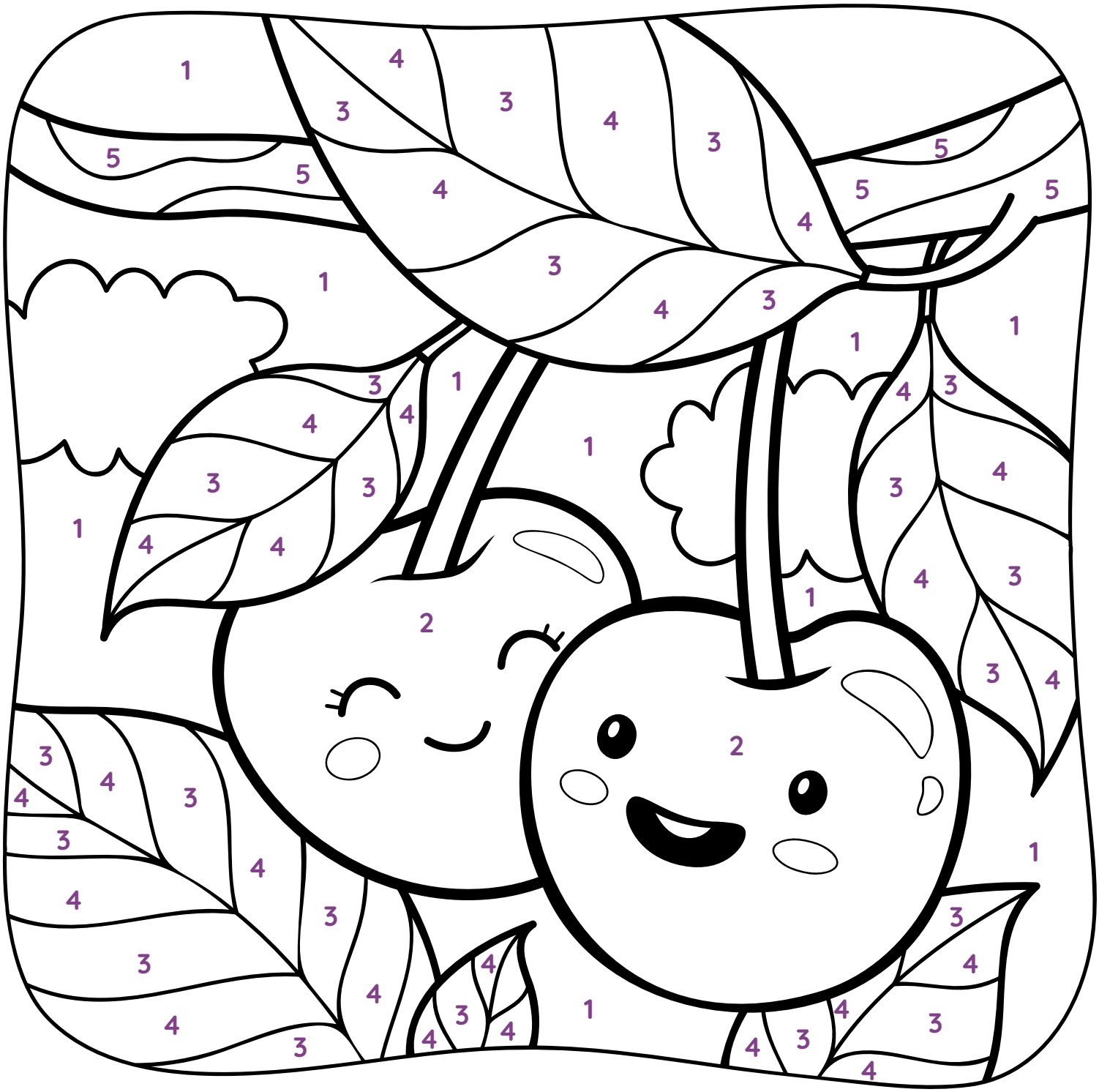

1 2 3 4 5

Aşağıdaki top sayısı kadar daireleri boya

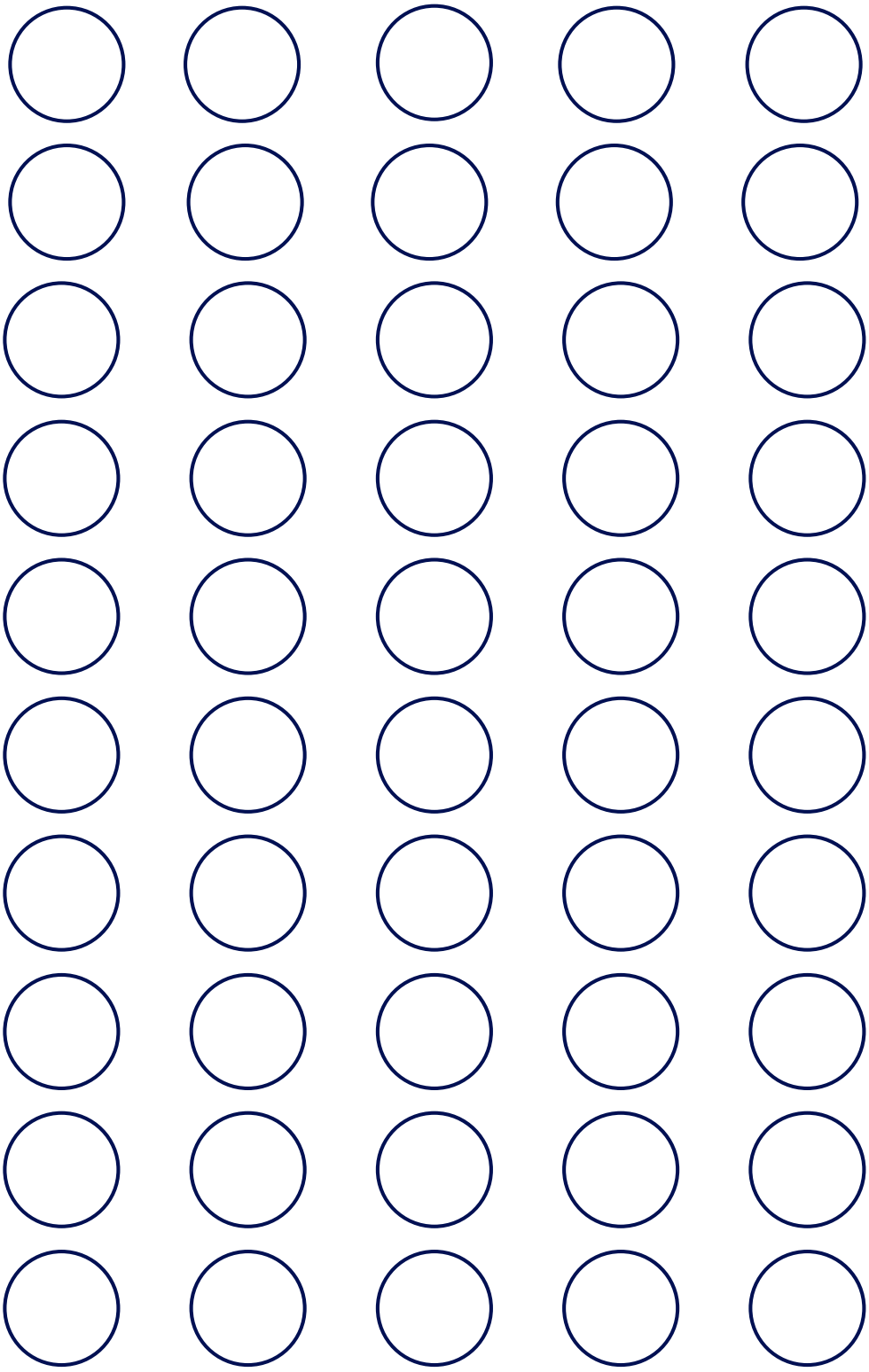

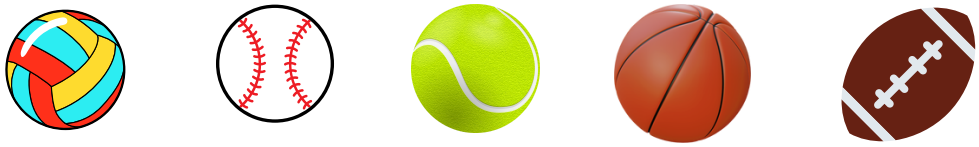

8 7 10 6 5

PINARIN ETKİNLİKLERİ

Resimleri tamamla istediğin renklerde boya

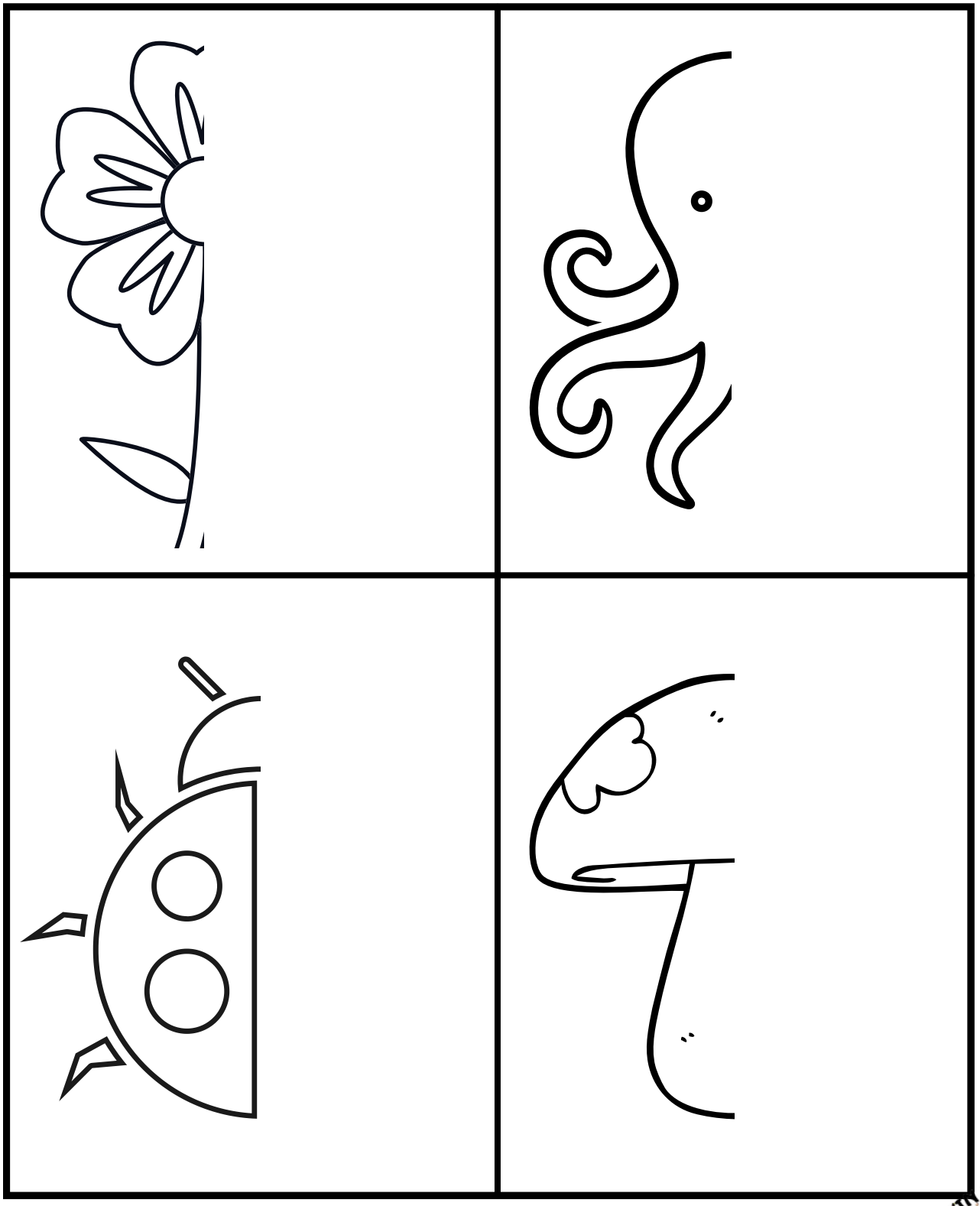

SİMETRİ

Resimleri tamamla ve boya

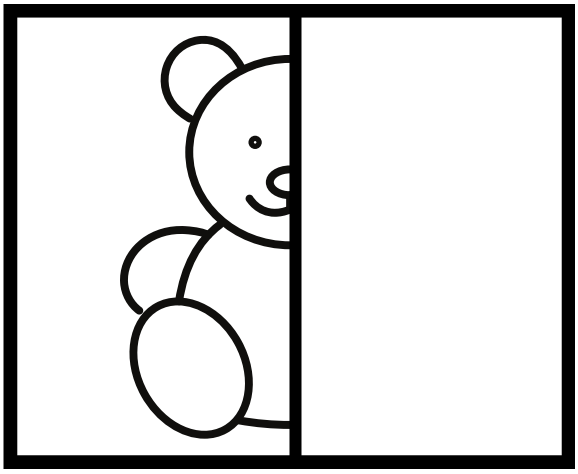

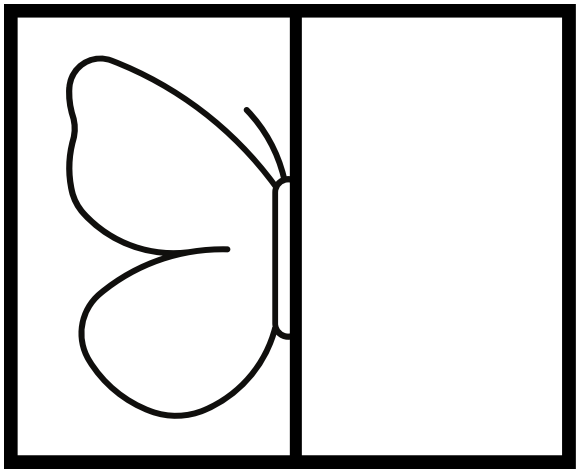

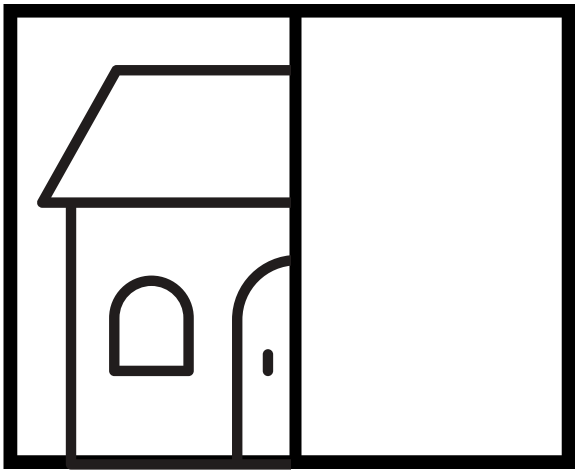

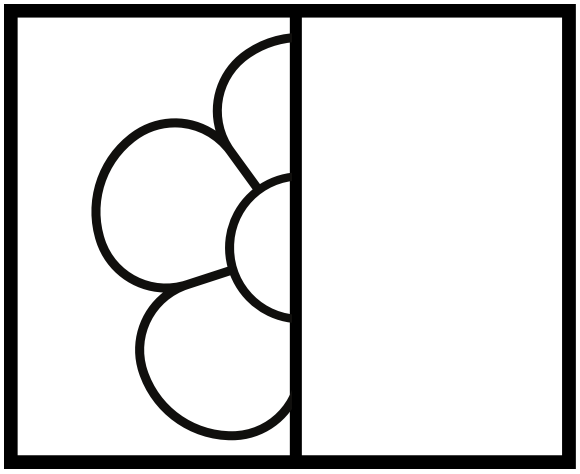

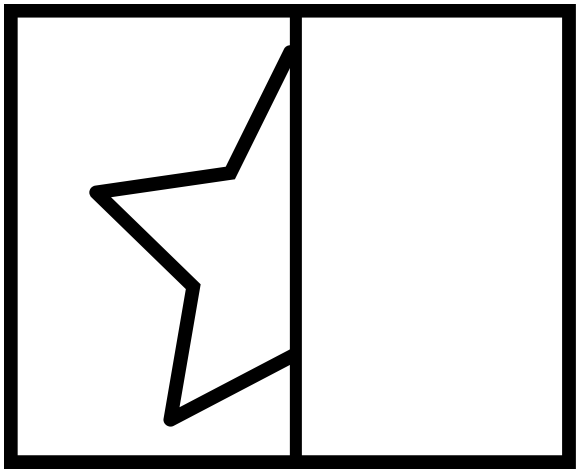

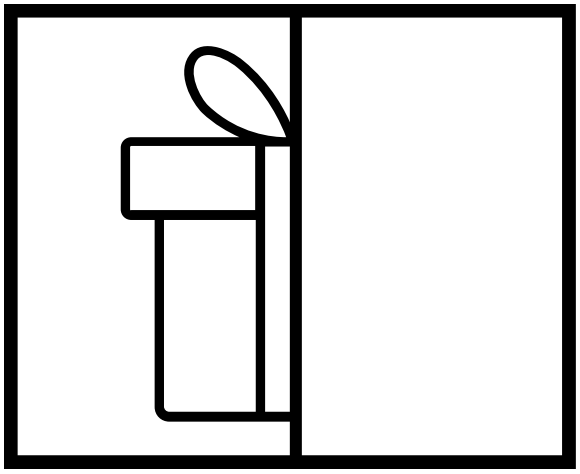

PINARIN ETKİNLİKLERİ

Şekilleri Kes-Yapıştır

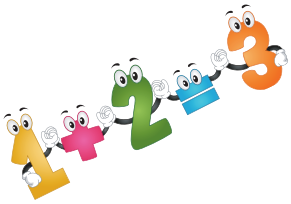

Aşağıdaki nesneleri kesip şekillerine göre uygun yere yapıştırın.

TOPLAMA YAPIYORUM

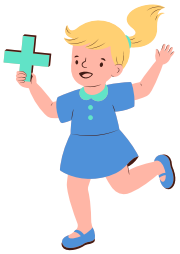

2 + 3 =	8 + 3 =
6 + 4 =	6 + 6 =
9 + 0 =	9 + 6 =
3 + 1 =	10 + 3 =
5 + 1 =	7 + 7 =
4 + 4 =	5 + 9 =
3 + 6 =	10 + 6 =

PINARIN ETKİNLİKLERİ

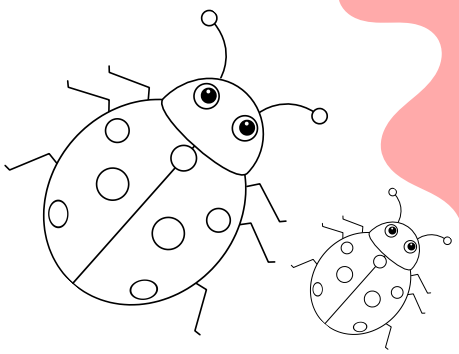

Uu

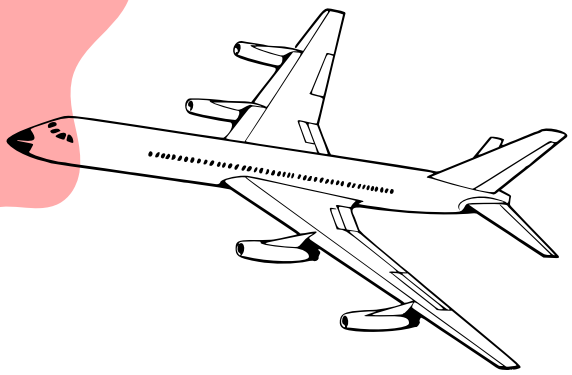

RINARIN ETKİNLİKLERİ

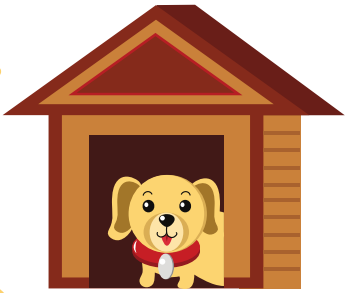

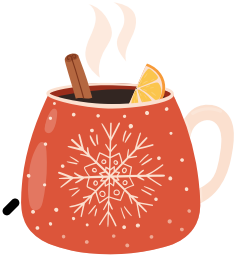

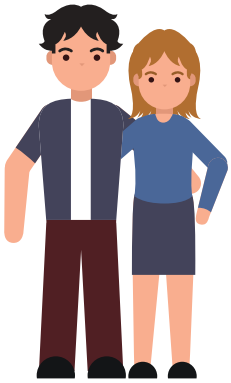

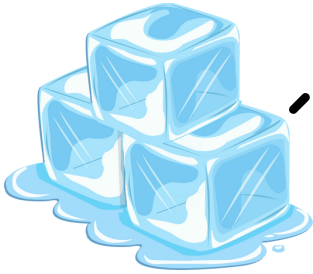

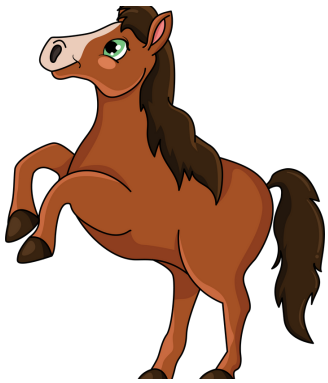

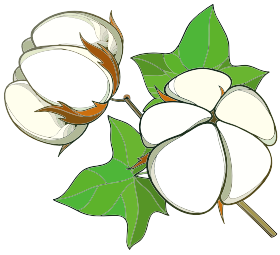

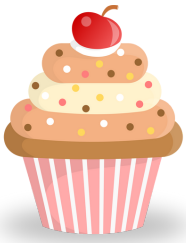

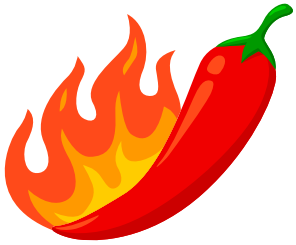

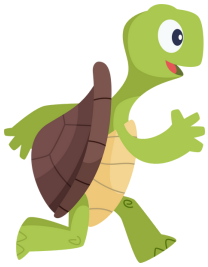

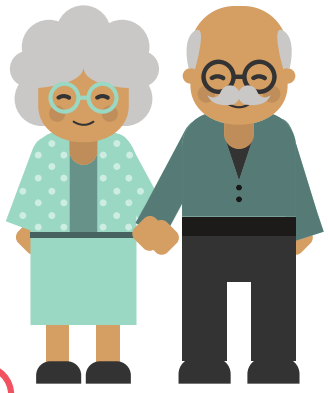

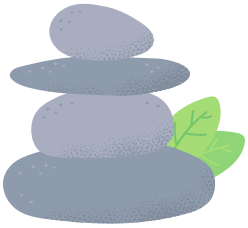

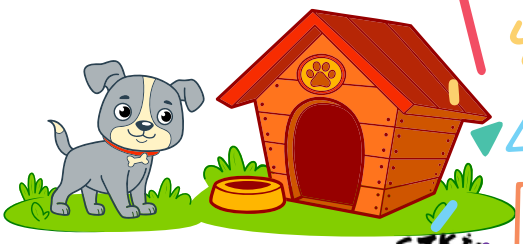

Aşağıdaki zıt kavramları bul ve birbiri ile eşleştir

PINARIN ETKİNLİKLERİ